Chapter 02
Tabular and Graphical Methods

True / False Questions

1. A frequency distribution for qualitative data groups these data into classes called intervals and records the total number of observations in each class.

   True False

2. The relative frequency of a category is calculated by dividing the category's frequency by the total number of observations.

   True False

3. The percent frequency of a category equals the frequency of the category multiplied by 100%.

   True False

4. A pie chart is a segmented circle that portrays the categories and relative sizes of some quantitative variable.

   True False

5. A bar chart depicts the frequency or relative frequency of each category of qualitative data as a bar rising vertically from the horizontal axis. It is also acceptable for the bar to extend horizontally from the vertical axis.

   True False

6. A bar chart may be displayed horizontally.

   True False

© 2014 by McGraw-Hill Education. This is proprietary material solely for authorized instructor use. Not authorized for sale or distribution in any manner. This document may not be copied, scanned, duplicated, forwarded, distributed, or posted on a website, in whole or part.

Visit TestBankDeal.com to get complete for all chapters

7. To approximate the width of a class in the creation of a bar chart, we may use this formula:

$$\frac{\text{Maximum value} - \text{Minimum value}}{\text{Number of classes}}.$$

True False

8. For quantitative data, a cumulative frequency distribution records the number of observations that fall below the upper limit of each class.

True False

9. For quantitative data, a cumulative relative frequency distribution records the proportion (fraction) of values that fall below the upper limit of each class.

True False

10. A histogram is a series of rectangles where the width and height of each rectangle represent the frequency (or relative frequency) and the width of the class, respectively.

True False

11. A polygon connects a series of neighboring points where each point represents the midpoint of a particular class and its associated frequency or relative frequency.

True False

12. An ogive is a graph that plots the cumulative frequency (or the cumulative relative frequency) of each class above the lower limit of the corresponding class.

True False

13. A stem-and-leaf diagram is useful in that it gives an overall picture of where quantitative data are centered and how the data are dispersed from the center.

True False

© 2014 by McGraw-Hill Education. This is proprietary material solely for authorized instructor use. Not authorized for sale or distribution in any manner. This document may not be copied, scanned, duplicated, forwarded, distributed, or posted on a website, in whole or part.

14. A scatterplot is a graphical tool that helps determine whether or not two quantitative variables are related.

True False

15. When constructing a scatterplot for two quantitative variables, we usually refer to one variable as x and another one as y. Typically, we graph x on the vertical axis and y on the horizontal axis.

True False

Multiple Choice Questions

16. Frequency distributions may be used to describe which of the following types of data?

A. Nominal and ordinal data only
B. Nominal and interval data only
C. Nominal, ordinal, and interval data only
D. Nominal, ordinal, interval, and ratio data

17. In order to summarize qualitative data, a useful tool is a _____.

A. histogram
B. frequency distribution
C. stem-and-leaf diagram
D. All of the Answers

© 2014 by McGraw-Hill Education. This is proprietary material solely for authorized instructor use. Not authorized for sale or distribution in any manner. This document may not be copied, scanned, duplicated, forwarded, distributed, or posted on a website, in whole or part.

18. For both qualitative and quantitative data, what is the difference between the relative frequency and the percent frequency?

A. The relative frequency equals the percent frequency multiplied by 100.
B. The percent frequency equals the relative frequency multiplied by 100.
C. As opposed to the relative frequency, the percent frequency is divided by the number of observations in the data set.
D. As opposed to the percent frequency, the relative frequency is divided by the number of observations in the data set.

19. For which of the following data sets will a pie chart be *most* useful?

A. Heights of high school freshmen
B. Ambient temperatures in the U.S. Capitol Building
C. Percentage of net sales by product for Lenovo in 2011
D. Growth rates of firms in a particular industry

© 2014 by McGraw-Hill Education. This is proprietary material solely for authorized instructor use. Not authorized for sale or distribution in any manner. This document may not be copied, scanned, duplicated, forwarded, distributed, or posted on a website, in whole or part.

20. Exhibit 2-1.

An auto parts chain asked customers to complete a survey rating the chain's customer service as average, above average, or below average. The following shows the results from the survey:

Average	Below Average	Average
Above Average	Above Average	Above Average
Below Average	Average	Average
Below Average	Average	Below Average
Below Average	Below Average	Below Average

Refer to Exhibit 2-1. The proportion of customers that felt the customer service was average is *closest* to _____.

A. 0.20

B. 0.33

C. 0.46

D. 0.53

© 2014 by McGraw-Hill Education. This is proprietary material solely for authorized instructor use. Not authorized for sale or distribution in any manner. This document may not be copied, scanned, duplicated, forwarded, distributed, or posted on a website, in whole or part.

21. Exhibit 2-1.

An auto parts chain asked customers to complete a survey rating the chain's customer service as average, above average, or below average. The following shows the results from the survey:

Average	Below Average	Average
Above Average	Above Average	Above Average
Below Average	Average	Average
Below Average	Average	Below Average
Below Average	Below Average	Below Average

Refer to Exhibit 2-1. A rating of Average or Above Average accounted for what number of responses to the survey?

A. 3

B. 7

C. 8

D. 10

22. Exhibit 2-2.

The following is a list of five of the world's busiest airports by passenger traffic for 2010.

Name	Location	# of Passengers (in millions)
Hartsfield-Jackson	Atlanta, Georgia, United States	89
Capital International	Beijing, China	74
London Heathrow	London, United Kingdom	67
O'Hare	Chicago, Illinois, United States	66
Tokyo	Tokyo, Japan	64

Refer to Exhibit 2-2. The percentage of passenger traffic in the five busiest airports that occurred in Asia is *closest* to _____.

A. 18%

B. 21%

C. 25%

D. 38%

© 2014 by McGraw-Hill Education. This is proprietary material solely for authorized instructor use. Not authorized for sale or distribution in any manner. This document may not be copied, scanned, duplicated, forwarded, distributed, or posted on a website, in whole or part.

23. **Exhibit 2-2.**

The following is a list of five of the world's busiest airports by passenger traffic for 2010.

Name	Location	# of Passengers (in millions)
Hartsfield-Jackson	Atlanta, Georgia, United States	89
Capital International	Beijing, China	74
London Heathrow	London, United Kingdom	67
O'Hare	Chicago, Illinois, United States	66
Tokyo	Tokyo, Japan	64

Refer to Exhibit 2-2. How many more millions of passengers flew out of Atlanta than flew out of Chicago?

A. 13

B. 21

C. 23

D. 25

© 2014 by McGraw-Hill Education. This is proprietary material solely for authorized instructor use. Not authorized for sale or distribution in any manner. This document may not be copied, scanned, duplicated, forwarded, distributed, or posted on a website, in whole or part.

24. Exhibit 2-3.

A city in California spent six million dollars repairing damage to its public buildings in 2010. The following table shows the categories where the money was directed.

Cause	Percent
Termites	22%
Water Damage	6%
Mold	12%
Earthquake	27%
Other	33%

Refer to Exhibit 2-3. How much did the city spend to fix damage caused by mold?

A. $360,000

B. $720,000

C. $1,440,000

D. $1,800,000

© 2014 by McGraw-Hill Education. This is proprietary material solely for authorized instructor use. Not authorized for sale or distribution in any manner. This document may not be copied, scanned, duplicated, forwarded, distributed, or posted on a website, in whole or part.

25. Exhibit 2-3.

A city in California spent six million dollars repairing damage to its public buildings in 2010. The following table shows the categories where the money was directed.

Cause	Percent
Termites	22%
Water Damage	6%
Mold	12%
Earthquake	27%
Other	33%

Refer to Exhibit 2-3. How much more did the city spend to fix damage caused by termites compared to the damage caused by water?

A. $360,000

B. $720,000

C. $960,000

D. $1,320,000

© 2014 by McGraw-Hill Education. This is proprietary material solely for authorized instructor use. Not authorized for sale or distribution in any manner. This document may not be copied, scanned, duplicated, forwarded, distributed, or posted on a website, in whole or part.

26. Exhibit 2-4.

Students in Professor Smith's Business Statistics course have evaluated the overall effectiveness of the professor's instruction on a five-point scale, where a score of 1 indicates very poor performance and a score of 5 indicates outstanding performance. The raw scores are displayed in the accompanying table:

1	4	4	5	5	3	4	3	4	1
5	5	4	4	2	3	3	2	3	3
4	5	5	5	5	3	2	3	3	2

Refer to Exhibit 2-4. What is the most common score given in the evaluations?

A. 2

B. 3

C. 4

D. 5

27. Exhibit 2-4.

Students in Professor Smith's Business Statistics course have evaluated the overall effectiveness of the professor's instruction on a five-point scale, where a score of 1 indicates very poor performance and a score of 5 indicates outstanding performance. The raw scores are displayed in the accompanying table:

1	4	4	5	5	3	4	3	4	1
5	5	4	4	2	3	3	2	3	3
4	5	5	5	5	3	2	3	3	2

Refer to Exhibit 2-4. What percentage of students gave Professor Smith an evaluation higher than 3?

A. 20%

B. 30%

C. 50%

D. 80%

© 2014 by McGraw-Hill Education. This is proprietary material solely for authorized instructor use. Not authorized for sale or distribution in any manner. This document may not be copied, scanned, duplicated, forwarded, distributed, or posted on a website, in whole or part.

28. Exhibit 2-4.

Students in Professor Smith's Business Statistics course have evaluated the overall effectiveness of the professor's instruction on a five-point scale, where a score of 1 indicates very poor performance and a score of 5 indicates outstanding performance. The raw scores are displayed in the accompanying table:

1	4	4	5	5	3	4	3	4	1
5	5	4	4	2	3	3	2	3	3
4	5	5	5	5	3	2	3	3	2

Refer to Exhibit 2-4. What percentage of students gave Professor Smith an evaluation of 2 or less?

A. 6.7%

B. 13.3%

C. 20%

D. 80%

29. Exhibit 2-4.

Students in Professor Smith's Business Statistics course have evaluated the overall effectiveness of the professor's instruction on a five-point scale, where a score of 1 indicates very poor performance and a score of 5 indicates outstanding performance. The raw scores are displayed in the accompanying table:

1	4	4	5	5	3	4	3	4	1
5	5	4	4	2	3	3	2	3	3
4	5	5	5	5	3	2	3	3	2

Refer to Exhibit 2-4. What is the relative frequency of the students who gave Professor Smith an evaluation of 3?

A. 0.3

B. 0.5

C. 9

D. 15

© 2014 by McGraw-Hill Education. This is proprietary material solely for authorized instructor use. Not authorized for sale or distribution in any manner. This document may not be copied, scanned, duplicated, forwarded, distributed, or posted on a website, in whole or part.

30.

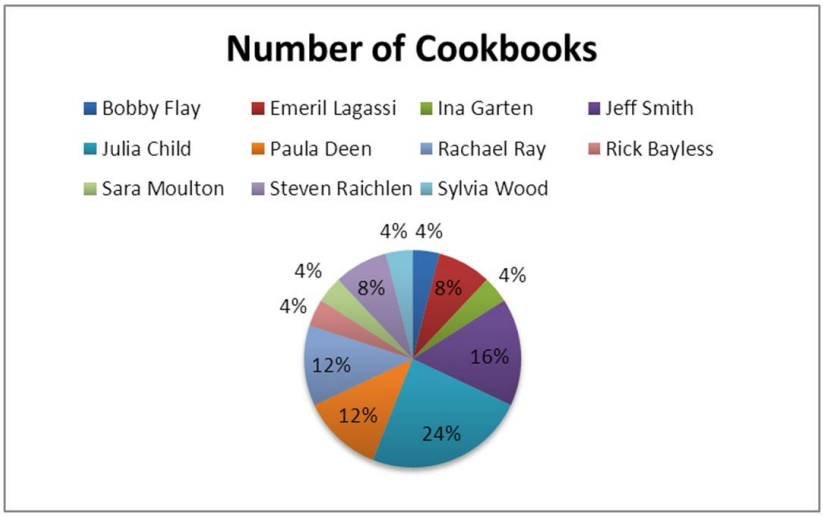

In the following pie chart representing a collection of cookbooks, which author has more titles?

A. Jeff Smith

B. Julia Child

C. Rachael Ray

D. Paula Deen

© 2014 by McGraw-Hill Education. This is proprietary material solely for authorized instructor use. Not authorized for sale or distribution in any manner. This document may not be copied, scanned, duplicated, forwarded, distributed, or posted on a website, in whole or part.

31.

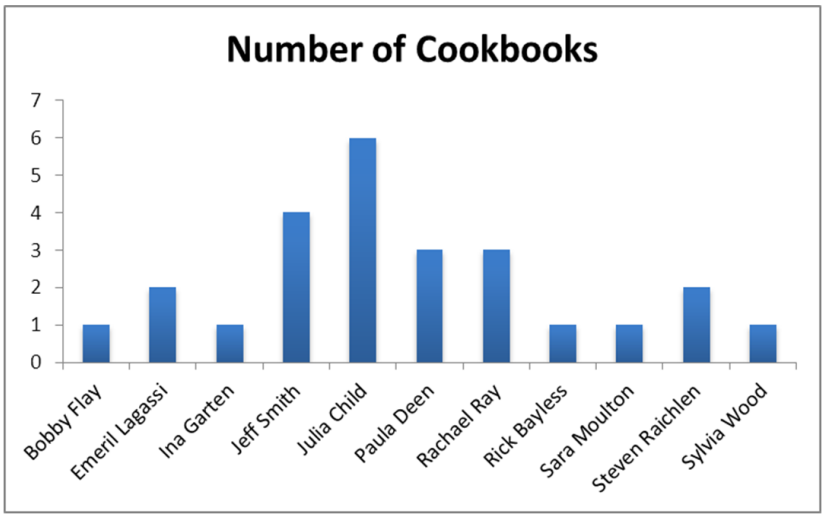

The accompanying chart shows the numbers of books written by each author in a collection of cookbooks. What type of chart is this?

A. Bar chart for qualitative data

B. Bar chart for quantitative data

C. Frequency histogram for qualitative data

D. Frequency histogram for quantitative data

© 2014 by McGraw-Hill Education. This is proprietary material solely for authorized instructor use. Not authorized for sale or distribution in any manner. This document may not be copied, scanned, duplicated, forwarded, distributed, or posted on a website, in whole or part.

32.

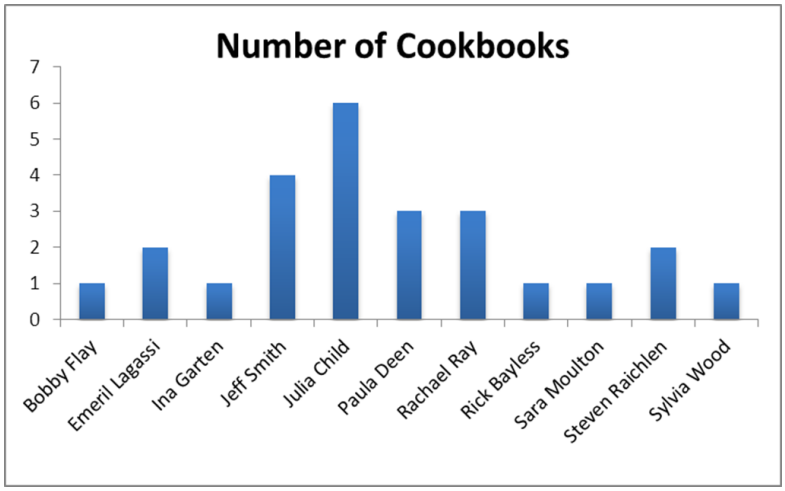

The accompanying chart shows the number of books written by each author in a collection of cookbooks. What type of data is being represented?

A. Quantitative, ordinal

B. Quantitative, ratio

C. Qualitative, nominal

D. Qualitative, ordinal

33. Horizontal bar charts are constructed by placing:

A. each category on the vertical axis and the appropriate range of values on the horizontal axis.

B. each category on the horizontal axis and the appropriate range of values on the vertical axis.

C. each interval of values on the vertical axis and the appropriate range of values on the horizontal axis.

D. None of the Answers.

© 2014 by McGraw-Hill Education. This is proprietary material solely for authorized instructor use. Not authorized for sale or distribution in any manner. This document may not be copied, scanned, duplicated, forwarded, distributed, or posted on a website, in whole or part.

34. When constructing a frequency distribution for quantitative data, it is important to remember that _____.

A. classes are mutually exclusive
B. classes are collectively exhaustive
C. the total number of classes usually ranges from 5 to 20
D. All of the Answers

35. Which of the following best describes a frequency distribution for qualitative data?

A. It groups data into histograms and records the proportion (fraction) of observations in each histogram.
B. It groups data into categories and records the number of observations in each category.
C. It groups data into intervals called classes and records the proportion (fraction) of observations in each class.
D. It groups data into intervals called classes and records the number of observations in each class.

36. What graphical tool is *best* used to display the relative frequency of grouped quantitative data?

A. Ogive
B. Pie chart
C. Bar chart
D. Histogram

© 2014 by McGraw-Hill Education. This is proprietary material solely for authorized instructor use. Not authorized for sale or distribution in any manner. This document may not be copied, scanned, duplicated, forwarded, distributed, or posted on a website, in whole or part.

37. Exhibit 2-5.

The following data represent scores on a pop quiz in a statistics section:

45	66	74	72
62	44	55	70
33	82	56	56
84	16	16	47
32	32	17	37

Refer to Exhibit 2-5. Suppose the data on quiz scores will be grouped into five classes. The width of the classes for a frequency distribution or histogram is *closest* to _____.

A. 10

B. 12

C. 14

D. 16

38. Exhibit 2-5.

The following data represent scores on a pop quiz in a statistics section:

45	66	74	72
62	44	55	70
33	82	56	56
84	16	16	47
32	32	17	37

Refer to Exhibit 2-5. Suppose the data are grouped into 5 classes, and one of them will be "30 up to 44"—that is, $\{x, 30 \le x < 44\}$. The frequency of this class is ____.

A. 0.20

B. 0.25

C. 4

D. 5

© 2014 by McGraw-Hill Education. This is proprietary material solely for authorized instructor use. Not authorized for sale or distribution in any manner. This document may not be copied, scanned, duplicated, forwarded, distributed, or posted on a website, in whole or part.

39. Exhibit 2-5.

The following data represent scores on a pop quiz in a statistics section:

45	66	74	72
62	44	55	70
33	82	56	56
84	16	16	47
32	32	17	37

Refer to Exhibit 2-5. Suppose the data are grouped into five classes, and one of them will be "30 up to 44"—that is, $\{x; 30 \leq x < 44\}$. The relative frequency of this class is ____.

A. 0.20

B. 0.25

C. 4

D. 5

40. Exhibit 2-6.

The following data represent the recent sales price (in $1,000s) of 24 homes in a midwestern city.

187	125	165	170
230	139	195	229
239	135	188	210
228	172	127	139
122	181	196	237
115	199	170	239

Refer to Exhibit 2-6. Suppose the data on house prices will be grouped into five classes. The width of the classes for a frequency distribution or histogram is *closest* to _____.

A. 15

B. 20

C. 25

D. 30

© 2014 by McGraw-Hill Education. This is proprietary material solely for authorized instructor use. Not authorized for sale or distribution in any manner. This document may not be copied, scanned, duplicated, forwarded, distributed, or posted on a website, in whole or part.

41. Exhibit 2-6.

The following data represent the recent sales price (in $1,000s) of 24 homes in a midwestern city.

187	125	165	170
230	139	195	229
239	135	188	210
228	172	127	139
122	181	196	237
115	199	170	239

Refer to Exhibit 2-6. Suppose the data are grouped into five classes, and one of them will be "115 up to 140"— that is, $\{x, 115 \leq x < 140\}$. The relative frequency of this class is _____.

A. 6/24

B. 7/24

C. 6

D. 7

© 2014 by McGraw-Hill Education. This is proprietary material solely for authorized instructor use. Not authorized for sale or distribution in any manner. This document may not be copied, scanned, duplicated, forwarded, distributed, or posted on a website, in whole or part.

42. Exhibit 2-6.

The following data represent the recent sales price (in $1,000s) of 24 homes in a midwestern city.

187	125	165	170
230	139	195	229
239	135	188	210
228	172	127	139
122	181	196	237
115	199	170	239

Refer to Exhibit 2-6. Suppose the data are grouped into five classes, and one of them will be "165 up to 190"— that is, $\{x, 165 \le x < 190\}$. The frequency of this class is _____.

A. 6/24

B. 7/24

C. 6

D. 7

43. Exhibit 2-7.

Thirty students at Eastside High School took the SAT on the same Saturday. Their raw scores are given next.

1450	1620	1800	1740	1650	1710	1900	1910	1950	1820
1800	2010	1780	1840	1490	1590	2350	2260	1870	1530
1620	1480	2390	1640	1830	1950	2000	1830	1980	2190

Refer to Exhibit 2-7. Consider a frequency distribution of the data that groups the data in classes of 1400 up to 1600, 1600 up to 1800, 1800 up to 2000, and so on. How many students scored at least 1800 but less than 2000?

A. 3

B. 7

C. 12

D. 18

© 2014 by McGraw-Hill Education. This is proprietary material solely for authorized instructor use. Not authorized for sale or distribution in any manner. This document may not be copied, scanned, duplicated, forwarded, distributed, or posted on a website, in whole or part.

44. Exhibit 2-7.

Thirty students at Eastside High School took the SAT on the same Saturday. Their raw scores are given next.

1450	1620	1800	1740	1650	1710	1900	1910	1950	1820
1800	2010	1780	1840	1490	1590	2350	2260	1870	1530
1620	1480	2390	1640	1830	1950	2000	1830	1980	2190

Refer to Exhibit 2-7. Consider a frequency distribution of the data that groups the data in classes of 1400 up to 1600, 1600 up to 1800, 1800 up to 2000, and so on. What percent of students scored less than 2200?

A. 10%

B. 20%

C. 80%

D. 90%

45. Exhibit 2-7.

Thirty students at Eastside High School took the SAT on the same Saturday. Their raw scores are given next.

1450	1620	1800	1740	1650	1710	1900	1910	1950	1820
1800	2010	1780	1840	1490	1590	2350	2260	1870	1530
1620	1480	2390	1640	1830	1950	2000	1830	1980	2190

Refer to Exhibit 2-7. Consider a frequency distribution of the data that groups the data in classes of 1400 up to 1600, 1600 up to 1800, 1800 up to 2000, and so on. What is the approximate relative frequency of students who scored more than 1600 but less than 1800?

A. 0.17

B. 0.23

C. 0.40

D. 0.77

© 2014 by McGraw-Hill Education. This is proprietary material solely for authorized instructor use. Not authorized for sale or distribution in any manner. This document may not be copied, scanned, duplicated, forwarded, distributed, or posted on a website, in whole or part.

46. Exhibit 2-7.

Thirty students at Eastside High School took the SAT on the same Saturday. Their raw scores are given next.

1450	1620	1800	1740	1650	1710	1900	1910	1950	1820
1800	2010	1780	1840	1490	1590	2350	2260	1870	1530
1620	1480	2390	1640	1830	1950	2000	1830	1980	2190

Refer to Exhibit 2-7. Consider a frequency distribution of the data that groups the data in classes of 1400 up to 1600, 1600 up to 1800, 1800 up to 2000, and so on. What graphical tool would you use to display the cumulative relative frequency of the grouped data?

A. Ogive

B. Polygon

C. Pie chart

D. Bar chart

47. Exhibit 2-8.

Consider the following frequency distribution.

Class	Frequency
12 up to 15	3
15 up to 18	6
18 up to 21	3
21 up to 24	4
24 up to 27	4

Refer to Exhibit 2-8. The total number of observations in the frequency distribution is _____.

A. 5

B. 6

C. 20

D. 24

© 2014 by McGraw-Hill Education. This is proprietary material solely for authorized instructor use. Not authorized for sale or distribution in any manner. This document may not be copied, scanned, duplicated, forwarded, distributed, or posted on a website, in whole or part.

48. Exhibit 2-8.

Consider the following frequency distribution.

Class	Frequency
12 up to 15	3
15 up to 18	6
18 up to 21	3
21 up to 24	4
24 up to 27	4

Refer to Exhibit 2-8. How many observations are at least 15 but less than 18?

A. 3

B. 4

C. 5

D. 6

49. Exhibit 2-8.

Consider the following frequency distribution.

Class	Frequency
12 up to 15	3
15 up to 18	6
18 up to 21	3
21 up to 24	4
24 up to 27	4

Refer to Exhibit 2-8. How many observations are less than 21?

A. 6

B. 12

C. 18

D. 24

© 2014 by McGraw-Hill Education. This is proprietary material solely for authorized instructor use. Not authorized for sale or distribution in any manner. This document may not be copied, scanned, duplicated, forwarded, distributed, or posted on a website, in whole or part.

50. Exhibit 2-8.

Consider the following frequency distribution.

Class	Frequency
12 up to 15	3
15 up to 18	6
18 up to 21	3
21 up to 24	4
24 up to 27	4

Refer to Exhibit 2-8. What proportion of the observations are at least 15 but less than 18?

A. 0.20

B. 0.25

C. 0.30

D. 0.35

51. Exhibit 2-8.

Consider the following frequency distribution.

Class	Frequency
12 up to 15	3
15 up to 18	6
18 up to 21	3
21 up to 24	4
24 up to 27	4

Refer to Exhibit 2-8. What proportion of the observations are less than 21?

A. 0.30

B. 0.60

C. 0.90

D. 1

© 2014 by McGraw-Hill Education. This is proprietary material solely for authorized instructor use. Not authorized for sale or distribution in any manner. This document may not be copied, scanned, duplicated, forwarded, distributed, or posted on a website, in whole or part.

52.

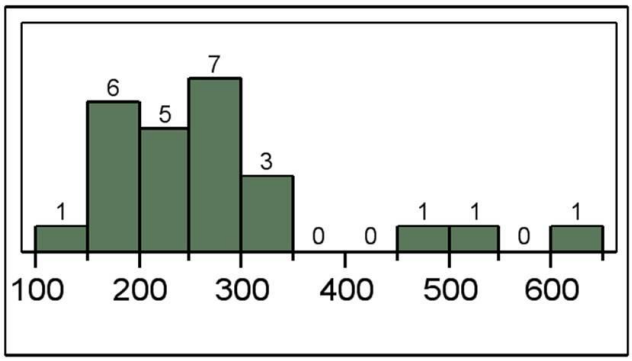

The following histogram represents the number of pages in each book within a collection. What is the frequency of books containing at least 250 but less than 300 pages?

A. 5

B. 6

C. 7

D. 12

53.

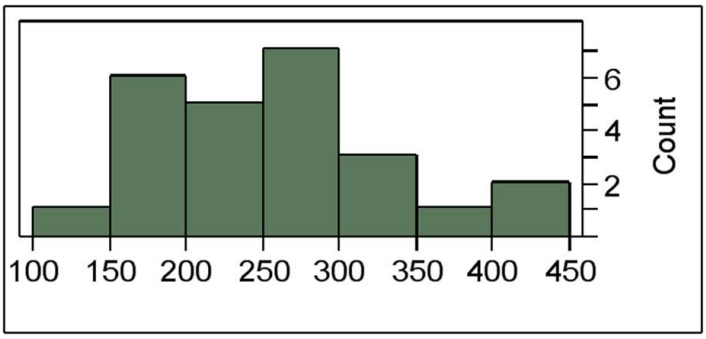

The following histogram represents the number of pages in each book within a collection. What is the frequency of books containing at least 200 but less than 250 pages?

A. 4

B. 5

C. 6

D. 7

© 2014 by McGraw-Hill Education. This is proprietary material solely for authorized instructor use. Not authorized for sale or distribution in any manner. This document may not be copied, scanned, duplicated, forwarded, distributed, or posted on a website, in whole or part.

54.

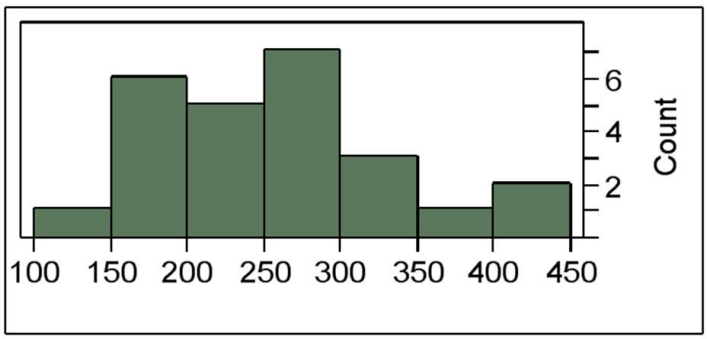

The following histogram represents the number of pages in each book within a collection. What is the frequency of books containing at least 250 but less than 400 pages?

A. 7

B. 10

C. 11

D. 12

55. Exhibit 2-9.

An analyst constructed the following frequency distribution on the monthly returns for 50 selected stocks:

Class (in percent)	Frequency
–10 up to 0	8
0 up to 10	25
10 up to 20	15
20 up to 30	2

Refer to Exhibit 2-9. The number of stocks with returns of 0% up to 10% is _____.

A. 2

B. 8

C. 15

D. 25

© 2014 by McGraw-Hill Education. This is proprietary material solely for authorized instructor use. Not authorized for sale or distribution in any manner. This document may not be copied, scanned, duplicated, forwarded, distributed, or posted on a website, in whole or part.

56. Exhibit 2-9.

An analyst constructed the following frequency distribution on the monthly returns for 50 selected stocks:

Class (in percent)	Frequency
–10 up to 0	8
0 up to 10	25
10 up to 20	15
20 up to 30	2

Refer to Exhibit 2-9. The number of stocks with returns of less than 10% is _____.

A. 8

B. 25

C. 33

D. 48

© 2014 by McGraw-Hill Education. This is proprietary material solely for authorized instructor use. Not authorized for sale or distribution in any manner. This document may not be copied, scanned, duplicated, forwarded, distributed, or posted on a website, in whole or part.

57. Exhibit 2-9.

An analyst constructed the following frequency distribution on the monthly returns for 50 selected stocks:

Class (in percent)	Frequency
–10 up to 0	8
0 up to 10	25
10 up to 20	15
20 up to 30	2

Refer to Exhibit 2-9. The proportion of stocks with returns of 0% up to 10% is _____.

A. 0.30

B. 0.50

C. 0.66

D. 0.80

© 2014 by McGraw-Hill Education. This is proprietary material solely for authorized instructor use. Not authorized for sale or distribution in any manner. This document may not be copied, scanned, duplicated, forwarded, distributed, or posted on a website, in whole or part.

58. Exhibit 2-9.

An analyst constructed the following frequency distribution on the monthly returns for 50 selected stocks:

Class (in percent)	Frequency
–10 up to 0	8
0 up to 10	25
10 up to 20	15
20 up to 30	2

Refer to Exhibit 2-9. The proportion of stocks with returns of less than 10% is _____.

A. 0.30

B. 0.50

C. 0.66

D. 0.80

© 2014 by McGraw-Hill Education. This is proprietary material solely for authorized instructor use. Not authorized for sale or distribution in any manner. This document may not be copied, scanned, duplicated, forwarded, distributed, or posted on a website, in whole or part.

59. Exhibit 2-10.

Automobiles traveling on a road with a posted speed limit of 65 miles per hour are checked for speed by a state police radar system. The following table is a frequency distribution of speeds.

Speed (miles per hour)	Frequency
45 up to 55	50
55 up to 65	325
65 up to 75	275
75 up to 85	25

Refer to Exhibit 2-10. How many of the cars traveled less than 75 miles per hour?

A. 275

B. 325

C. 650

D. 675

© 2014 by McGraw-Hill Education. This is proprietary material solely for authorized instructor use. Not authorized for sale or distribution in any manner. This document may not be copied, scanned, duplicated, forwarded, distributed, or posted on a website, in whole or part.

60. Exhibit 2-10.

Automobiles traveling on a road with a posted speed limit of 65 miles per hour are checked for speed by a state police radar system. The following table is a frequency distribution of speeds.

Speed (miles per hour)	Frequency
45 up to 55	50
55 up to 65	325
65 up to 75	275
75 up to 85	25

Refer to Exhibit 2-10. What proportion of the cars traveled at least 55 but less than 65 miles per hour?

A. 0.33

B. 0.48

C. 0.56

D. 0.80

© 2014 by McGraw-Hill Education. This is proprietary material solely for authorized instructor use. Not authorized for sale or distribution in any manner. This document may not be copied, scanned, duplicated, forwarded, distributed, or posted on a website, in whole or part.

61. Exhibit 2-10.

Automobiles traveling on a road with a posted speed limit of 65 miles per hour are checked for speed by a state police radar system. The following table is a frequency distribution of speeds.

Speed (miles per hour)	Frequency
45 up to 55	50
55 up to 65	325
65 up to 75	275
75 up to 85	25

Refer to Exhibit 2-10. When using a polygon to graph quantitative data, what does each point represent?

A. The lower limit of a particular class and its width
B. The midpoint of a particular class and its associated frequency or relative frequency
C. The midpoint of a particular class and its associated cumulative frequency or cumulative relative frequency
D. The upper limit of a particular class and its associated cumulative frequency or cumulative relative frequency

© 2014 by McGraw-Hill Education. This is proprietary material solely for authorized instructor use. Not authorized for sale or distribution in any manner. This document may not be copied, scanned, duplicated, forwarded, distributed, or posted on a website, in whole or part.

62. The accompanying table shows students' scores from the final exam in a history course.

Scores	Cumulative Frequency
50 up to 60	12
60 up to 70	33
70 up to 80	64
80 up to 90	88
90 up to 100	100

How many of the students scored at least 70 but less than 90?

A. 24

B. 31

C. 55

D. 88

63. The following table shows the number of payroll jobs the government added during the years it added jobs (since 1973). The jobs are in thousands.

Gov't Jobs Added	Frequency
100 up to 200	5
200 up to 300	8
300 up to 400	7
400 up to 500	5
500 up to 600	1

Approximately what percent of the time did the government add 200,000 or more jobs?

A. 19%

B. 50%

C. 77%

D. 81%

© 2014 by McGraw-Hill Education. This is proprietary material solely for authorized instructor use. Not authorized for sale or distribution in any manner. This document may not be copied, scanned, duplicated, forwarded, distributed, or posted on a website, in whole or part.

64. Exhibit 2-11.

The accompanying relative frequency distribution represents the last year car sales for the sales force at Kelly's Mega Used Car Center.

Car Sales	Relative Frequency
35 up to 45	0.07
45 up to 55	0.15
55 up to 65	0.31
65 up to 75	0.22
75 up to 85	0.25

Refer to Exhibit 2-11. If Kelly's employs 100 salespeople, how many of these salespeople have sold at least 35 but less than 45 cars in the last year?

A. 5

B. 7

C. 10

D. 15

© 2014 by McGraw-Hill Education. This is proprietary material solely for authorized instructor use. Not authorized for sale or distribution in any manner. This document may not be copied, scanned, duplicated, forwarded, distributed, or posted on a website, in whole or part.

65. Exhibit 2-11.

The accompanying relative frequency distribution represents the last year car sales for the sales force at Kelly's Mega Used Car Center.

Car Sales	Relative Frequency
35 up to 45	0.07
45 up to 55	0.15
55 up to 65	0.31
65 up to 75	0.22
75 up to 85	0.25

Refer to Exhibit 2-11. If Kelly's employs 100 salespeople, how many of these salespeople have sold at least 45 but less than 65 cars in the last year?

A. 15

B. 31

C. 40

D. 46

© 2014 by McGraw-Hill Education. This is proprietary material solely for authorized instructor use. Not authorized for sale or distribution in any manner. This document may not be copied, scanned, duplicated, forwarded, distributed, or posted on a website, in whole or part.

66. Exhibit 2-11.

The accompanying relative frequency distribution represents the last year car sales for the sales force at Kelly's Mega Used Car Center.

Car Sales	Relative Frequency
35 up to 45	0.07
45 up to 55	0.15
55 up to 65	0.31
65 up to 75	0.22
75 up to 85	0.25

Refer to Exhibit 2-11. If Kelly's employs 100 salespeople, how many of these salespeople have sold at least 65 cars in the last year?

A. 22

B. 25

C. 31

D. 47

67. When displaying quantitative data, what is an ogive used to plot?

A. Frequency or relative frequency of each class against the midpoint of the corresponding class

B. Cumulative frequency or cumulative relative frequency of each class against the upper limit of the corresponding class

C. Frequency or relative frequency of each class against the midpoint of the corresponding class and Cumulative frequency or cumulative relative frequency of each class against the upper limit of the corresponding class

D. None of the Answers

© 2014 by McGraw-Hill Education. This is proprietary material solely for authorized instructor use. Not authorized for sale or distribution in any manner. This document may not be copied, scanned, duplicated, forwarded, distributed, or posted on a website, in whole or part.

68. How does an ogive differ from a polygon?

A. An ogive is used for qualitative data, while a polygon is used for quantitative data.
B. An ogive is used for quantitative data, while a polygon is used for qualitative data.
C. An ogive is a graphical depiction of a frequency or relative distribution, while a polygon is a graphical depiction of a cumulative frequency or cumulative relative frequency distribution.
D. An ogive is a graphical depiction of a cumulative frequency or cumulative relative frequency distribution, while a polygon is a graphical depiction of a frequency or relative frequency distribution.

69.

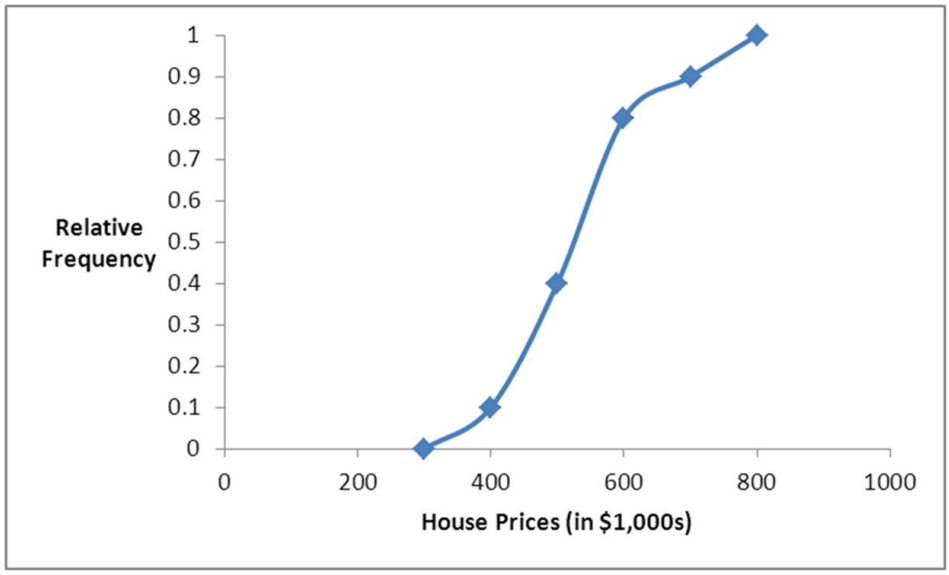

Exhibit 2-12.

Recent home sales in a suburb of Washington, D.C., are shown in the accompanying ogive.

Refer to Exhibit 2-12. Approximate the percentage of houses that sold for less than $600,000.

A. 60%
B. 70%
C. 80%
D. 90%

© 2014 by McGraw-Hill Education. This is proprietary material solely for authorized instructor use. Not authorized for sale or distribution in any manner. This document may not be copied, scanned, duplicated, forwarded, distributed, or posted on a website, in whole or part.

70.

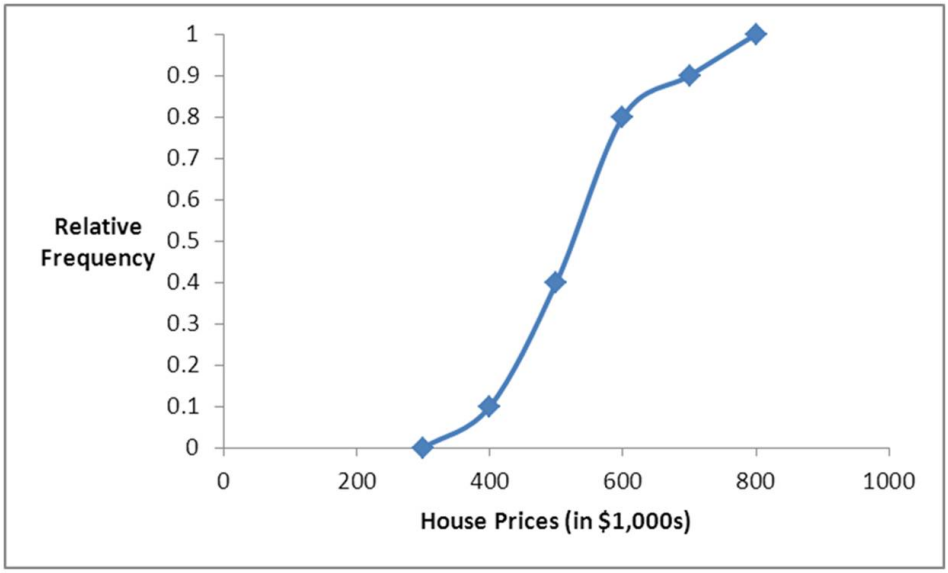

Exhibit 2-12.

Recent home sales in a suburb of Washington, D.C., are shown in the accompanying ogive.

Refer to Exhibit 2-12. Approximate the percentage of houses that sold for more than $500,000.

A. 40%

B. 50%

C. 60%

D. 70%

© 2014 by McGraw-Hill Education. This is proprietary material solely for authorized instructor use. Not authorized for sale or distribution in any manner. This document may not be copied, scanned, duplicated, forwarded, distributed, or posted on a website, in whole or part.

71.

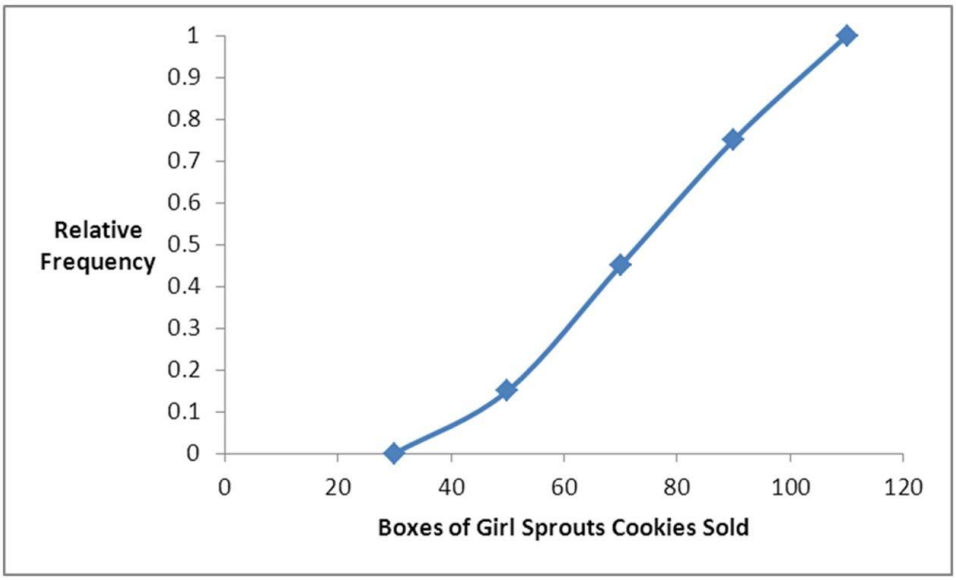

Exhibit 2-13.

The organization of the Girl Sprouts has completed its annual cookie drive. The sales are reported in the accompanying ogive.

Refer to Exhibit 2-13. Approximate the percentage of girls who sold less than 90 boxes of cookies.

A. 45%

B. 55%

C. 65%

D. 75%

© 2014 by McGraw-Hill Education. This is proprietary material solely for authorized instructor use. Not authorized for sale or distribution in any manner. This document may not be copied, scanned, duplicated, forwarded, distributed, or posted on a website, in whole or part.

72.

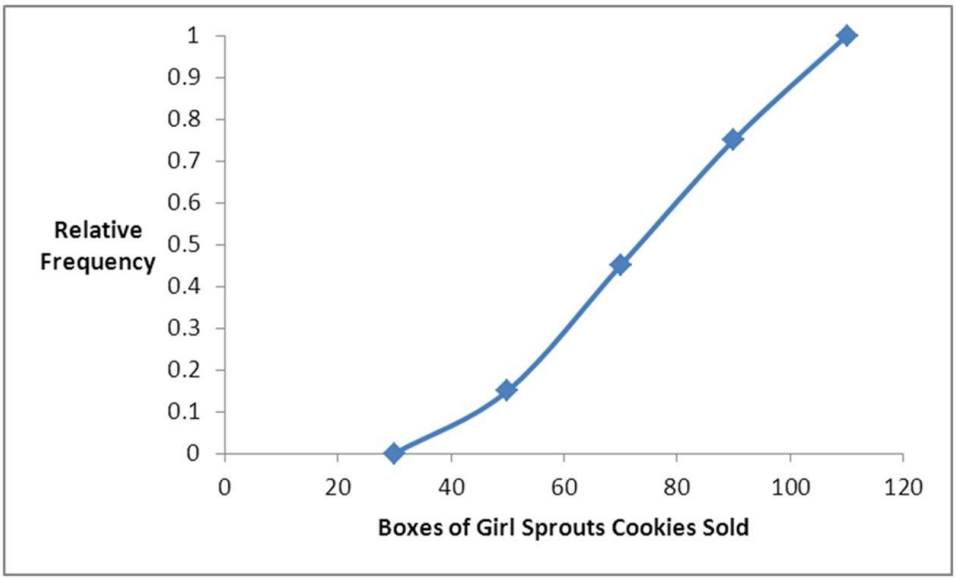

Exhibit 2-13.

The organization of the Girl Sprouts has completed its annual cookie drive. The sales are reported in the accompanying ogive.

Refer to Exhibit 2-13. Approximate the percentage of girls who sold more than 70 boxes of cookies.

A. 45%

B. 55%

C. 65%

D. 75%

73. A stem-and-leaf diagram is constructed by separating each value of a data set into two parts. What are these parts?

A. Stem consisting of the last digit and leaf consisting of the leftmost digits

B. Stem consisting of the leftmost digits and leaf consisting of the second digit

C. Stem consisting of the second digit and leaf consisting of the last digit

D. Stem consisting of the leftmost digits and leaf consisting of the last digit

© 2014 by McGraw-Hill Education. This is proprietary material solely for authorized instructor use. Not authorized for sale or distribution in any manner. This document may not be copied, scanned, duplicated, forwarded, distributed, or posted on a website, in whole or part.

74. Exhibit 2-14.

In the accompanying stem-and-leaf diagram, the values in the stem and leaf portions represent 10s and 1s digits, respectively.

Stem	Leaf
1	3 5 6 8 8 9
2	0 1 2 2 3 5 6 6 8 8 8 9
3	0 1 2 2 8
4	2 2

Refer to Exhibit 2-14. Which of the following numbers appears in the stem-and-leaf diagram?

A. 3800

B. 380

C. 38

D. 3.8

75. Exhibit 2-14.

In the accompanying stem-and-leaf diagram, the values in the stem and leaf portions represent 10s and 1s digits, respectively.

Stem	Leaf
1	3 5 6 8 8 9
2	0 1 2 2 3 5 6 6 8 8 8 9
3	0 1 2 2 8
4	2 2

Refer to Exhibit 2-14. What would be the frequency of the class 35 up to 45, that is $\{x, 35 \leq x < 45\}$?

A. 0

B. 1

C. 2

D. 3

© 2014 by McGraw-Hill Education. This is proprietary material solely for authorized instructor use. Not authorized for sale or distribution in any manner. This document may not be copied, scanned, duplicated, forwarded, distributed, or posted on a website, in whole or part.

76. Exhibit 2-14.

In the accompanying stem-and-leaf diagram, the values in the stem and leaf portions represent 10s and 1s digits, respectively.

Stem	Leaf
1	3 5 6 8 8 9
2	0 1 2 2 3 5 6 6 8 8 8 9
3	0 1 2 2 8
4	2 2

Refer to Exhibit 2-14. How many values are at least 25 but less than 35?

A. 10

B. 11

C. 12

D. 13

77. Exhibit 2-14.

In the accompanying stem-and-leaf diagram, the values in the stem and leaf portions represent 10s and 1s digits, respectively.

Stem	Leaf
1	3 5 6 8 8 9
2	0 1 2 2 3 5 6 6 8 8 8 9
3	0 1 2 2 8
4	2 2

Refer to Exhibit 2-14. Find the frequency associated with data values that are more than 28.

A. 8

B. 9

C. 10

D. 11

© 2014 by McGraw-Hill Education. This is proprietary material solely for authorized instructor use. Not authorized for sale or distribution in any manner. This document may not be copied, scanned, duplicated, forwarded, distributed, or posted on a website, in whole or part.

78. Exhibit 2-14.

In the accompanying stem-and-leaf diagram, the values in the stem and leaf portions represent 10s and 1s digits, respectively.

Stem	Leaf
1	3 5 6 8 8 9
2	0 1 2 2 3 5 6 6 8 8 8 9
3	0 1 2 2 8
4	2 2

Refer to Exhibit 2-14. The stem-and-leaf diagram shows that the distribution is _____.

A. symmetric

B. positively skewed

C. negatively skewed

D. None of the Answers

79. The following stem-and-leaf diagram shows the speeds in miles per hour (mph) of 14 cars approaching a toll booth on a bridge in Oakland, California.

Stem	Leaf
2	5 6 6 7 9
3	4 7 7 8 9
4	0 0 2 3

How many of the cars were traveling faster than 25 mph but slower than 40 mph?

A. 8

B. 9

C. 10

D. 12

© 2014 by McGraw-Hill Education. This is proprietary material solely for authorized instructor use. Not authorized for sale or distribution in any manner. This document may not be copied, scanned, duplicated, forwarded, distributed, or posted on a website, in whole or part.

80. The following stem-and-leaf diagram shows the last 20 dividend payments (in cents) paid by Proctor and Gamble.

Stem	Leaf
3	1 5 5 5 5
4	0 0 0 0 4 4 4 4 4 8 8 8
5	3 3 3

The most common dividend payment is _____.

A. 0.35

B. 0.40

C. 0.44

D. 0.48

81. What may be revealed from a scatterplot?

A. No relationship between two variables

B. A linear relationship between two variables

C. A curvilinear relationship between two variables

D. All of the Answers

© 2014 by McGraw-Hill Education. This is proprietary material solely for authorized instructor use. Not authorized for sale or distribution in any manner. This document may not be copied, scanned, duplicated, forwarded, distributed, or posted on a website, in whole or part.

82.

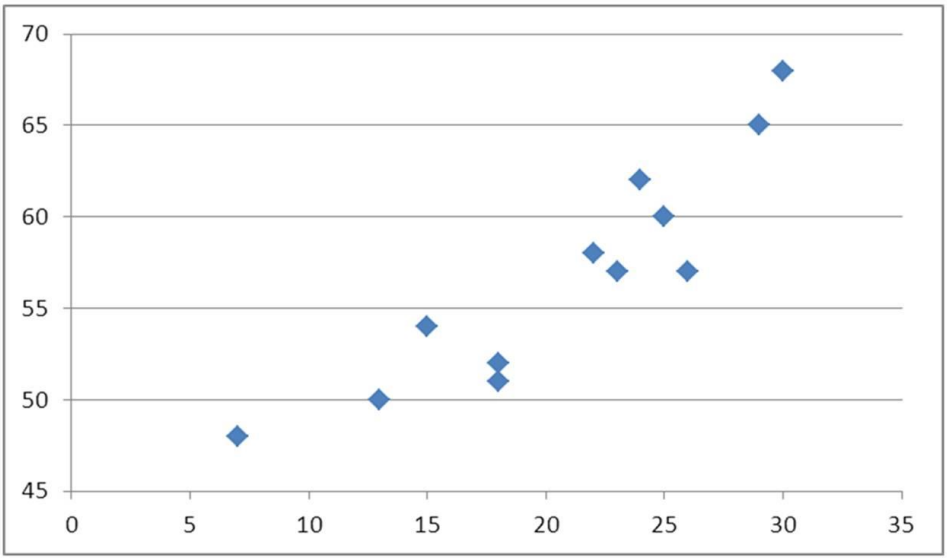

What type of relationship is indicated in the scatterplot?

A. No relationship

B. A negative linear relationship

C. A negative curvilinear relationship

D. A positive linear or curvilinear relationship

© 2014 by McGraw-Hill Education. This is proprietary material solely for authorized instructor use. Not authorized for sale or distribution in any manner. This document may not be copied, scanned, duplicated, forwarded, distributed, or posted on a website, in whole or part.

83.

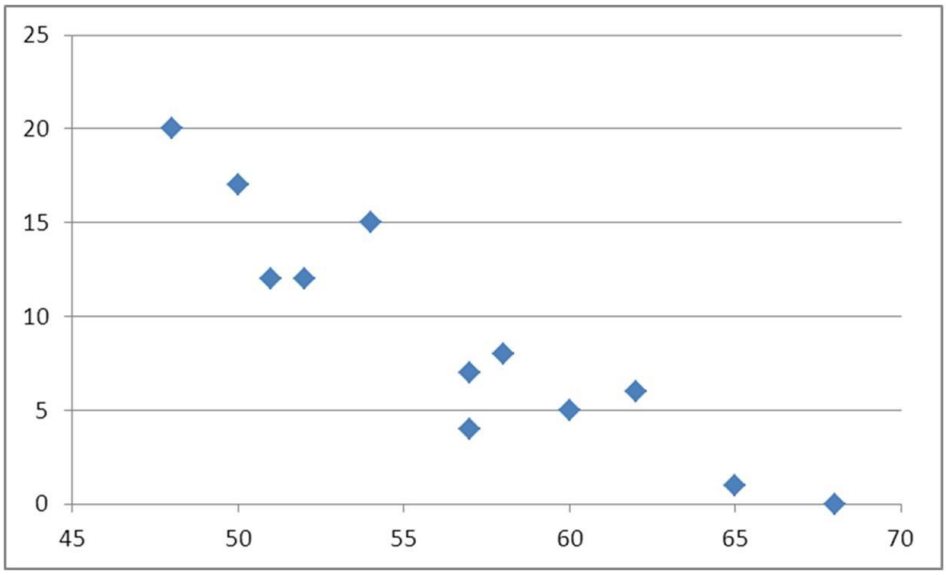

What type of relationship is indicated in the scatterplot?

A. No relationship

B. A negative linear relationship

C. A positive linear relationship

D. A positive curvilinear relationship

© 2014 by McGraw-Hill Education. This is proprietary material solely for authorized instructor use. Not authorized for sale or distribution in any manner. This document may not be copied, scanned, duplicated, forwarded, distributed, or posted on a website, in whole or part.

84.

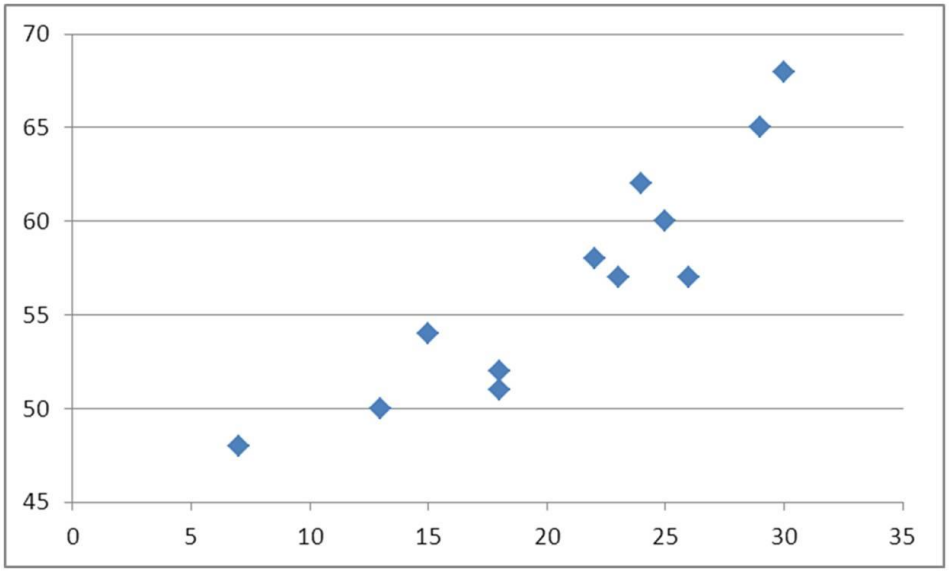

What type of relationship is indicated in the scatterplot?

A. No relationship

B. A negative linear relationship

C. A negative curvilinear relationship

D. A positive linear or curvilinear relationship

85. Use the following data to construct a scatterplot. What type of relationship is implied?

x	3	6	10	14	18	23
y	34	28	20	12	5	0

A. No relationship

B. A positive relationship

C. A negative relationship

D. Not enough information to answer

© 2014 by McGraw-Hill Education. This is proprietary material solely for authorized instructor use. Not authorized for sale or distribution in any manner. This document may not be copied, scanned, duplicated, forwarded, distributed, or posted on a website, in whole or part.

86. Use the following data to construct a scatterplot. What type of relationship is implied?

x	1	5	9	14	18	23
y	2	4	7	12	15	20

A. No relationship

B. A positive relationship

C. A negative relationship

D. Not enough information to answer

87.

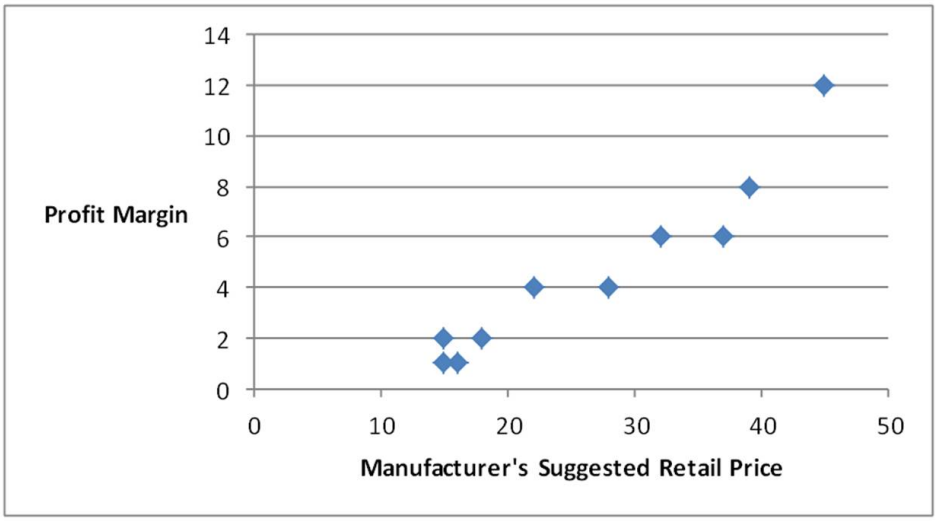

A car dealership created a scatterplot showing the manufacturer's retail price and profit margin for the cars they have on their lot.

As the manufacturer's suggested retail price increases, the profit margin tends to:

A. increase.

B. decrease.

C. stay the same.

D. None of the Answers

© 2014 by McGraw-Hill Education. This is proprietary material solely for authorized instructor use. Not authorized for sale or distribution in any manner. This document may not be copied, scanned, duplicated, forwarded, distributed, or posted on a website, in whole or part.

Short Answer Questions

88. A survey of 400 unemployed people was completed at a job fair. Each person was asked to categorize his/her job interests. The accompanying relative frequency distribution was constructed.

Field	Relative Frequency
Management	0.15
Business and financial operations	0.20
Computer and mathematical	0.10
Life, physical, and social science	0.30
Community and social service	0.25

a. Construct the corresponding frequency distribution. How many of these people designated that the computer and mathematical industry was their job interest?

b. Construct a pie chart.

© 2014 by McGraw-Hill Education. This is proprietary material solely for authorized instructor use. Not authorized for sale or distribution in any manner. This document may not be copied, scanned, duplicated, forwarded, distributed, or posted on a website, in whole or part.

89. A hair stylist records the hair color of her 25 most recent appointments, classifying the color as blonde, brown, black, or red. Her data set is displayed next.

Red	Blonde	Black	Red	Blonde
Blonde	Black	Blonde	Red	Blonde
Brown	Black	Red	Blonde	Brown
Brown	Red	Black	Black	Red
Brown	Black	Brown	Blonde	Blonde

a. Construct a frequency and relative frequency distribution of the hair color of the stylist's customers.

b. Construct a pie chart. Which hair color is the most common among the stylist's customers?

c. Create a bar chart to display the frequency distribution. How many customers had black hair?

© 2014 by McGraw-Hill Education. This is proprietary material solely for authorized instructor use. Not authorized for sale or distribution in any manner. This document may not be copied, scanned, duplicated, forwarded, distributed, or posted on a website, in whole or part.

90. The following table lists some of the busiest ports in the world based on the number of containers in 2010.

Location of Port	Number of Containers (in millions)
Shanghai	29
Singapore	28
Hong Kong	24
Rotterdam	11
Los Angeles	7
New York	5

Construct a pie chart to summarize the data. Approximately what percent of the total number of containers go through Hong Kong?

© 2014 by McGraw-Hill Education. This is proprietary material solely for authorized instructor use. Not authorized for sale or distribution in any manner. This document may not be copied, scanned, duplicated, forwarded, distributed, or posted on a website, in whole or part.

91.

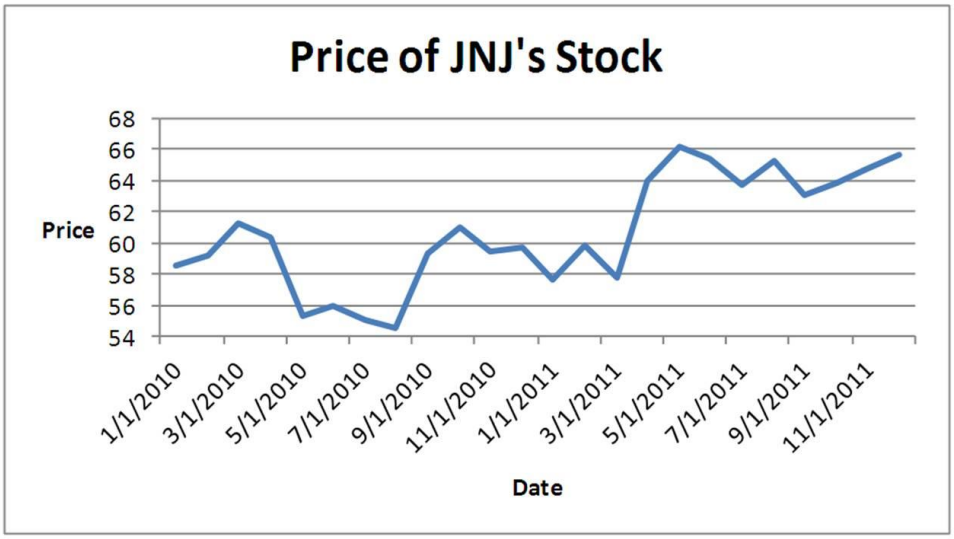

Johnson and Johnson (JNJ) is a consumer staples company. Consumer staples are products people need and buy even during times of financial hardship. Do you think JNJ will have a volatile stock price? Does the accompanying graph accurately depict the volatility of JNJ stock? Explain.

© 2014 by McGraw-Hill Education. This is proprietary material solely for authorized instructor use. Not authorized for sale or distribution in any manner. This document may not be copied, scanned, duplicated, forwarded, distributed, or posted on a website, in whole or part.

92. Each month the Bureau of Labor Statistics reports the number of people (in thousands) employed in the United States by age. The accompanying frequency distribution shows the results for August 2011 (Source: http://data.bls.gov/pdq/SurveyOutputServlet).

Age	Frequency
16 to 19	4794
20 to 24	13,273
25 to 34	30,789
35 to 44	30,021
45 to 54	32,798
55 and over	28,660

a. Construct a relative frequency distribution. What proportion of workers is between 20 and 24 years old?

b. Construct a cumulative relative frequency distribution. What proportion of workers is younger than 35 years old?

c. Construct a relative frequency histogram.

© 2014 by McGraw-Hill Education. This is proprietary material solely for authorized instructor use. Not authorized for sale or distribution in any manner. This document may not be copied, scanned, duplicated, forwarded, distributed, or posted on a website, in whole or part.

93. The following table displays the top 40 American League batting averages of the 2011 season.

Player	Batting Average	Player	Batting Average
Miguel Cabrera	0.344	Yunel Escobar	0.290
Adrian Gonzalez	0.338	Vladimir Guerrero	0.290
Michael Young	0.338	Alberto Callaspo	0.288
Victor Martinez	0.33	Howard Kendrick	0.285
Jacoby Ellsbury	0.321	Jeff Francoeur	0.285
David Ortiz	0.309	Nick Markakis	0.284
Dustin Pedroia	0.307	Michael Cuddyer	0.284
Casey Kotchman	0.306	Adam Jones	0.280
Melky Cabrera	0.305	Elvis Andrus	0.279
Alex Gordon	0.303	Erick Aybar	0.279
Jose Bautista	0.302	Juan Pierre	0.279
Robinson Cano	0.302	Matt Joyce	0.277
Paul Konerko	0.300	Asdrubal Cabrera	0.273
Jhonny Peralta	0.299	Edwin Encarnacion	0.272
Josh Hamilton	0.298	Ichiro Suzuki	0.272
Derek Jeter	0.297	Peter Bourjos	0.271
Adrian Beltre	0.296	J.J. Hardy	0.269
Alex Avila	0.295	Alexei Ramirez	0.269
Eric Hosmer	0.293	Ben Zobrist	0.269
Billy Butler	0.291	Delmon Young	0.268

Source: http://www.espn.com.

a. Construct frequency, relative frequency, and cumulative relative frequency distributions that group the data in classes of 0.265 up to 0.280, 0.280 up to 0.295, 0.295 up to 0.310, and so on.
b. How many of these players have a batting average above 0.340? What proportion of these players has a batting average of at least 0.280 but below 0.295? What percentage of these players has a batting average below 0.325?
c. Construct a relative frequency histogram. Is the distribution symmetric? If not, is it positively or negatively skewed?
d. Construct an ogive.
e. Using the ogive, approximately what proportion of the players in this group has a batting average above 0.290?

© 2014 by McGraw-Hill Education. This is proprietary material solely for authorized instructor use. Not authorized for sale or distribution in any manner. This document may not be copied, scanned, duplicated, forwarded, distributed, or posted on a website, in whole or part.

94. The following table shows analyst sentiment ratings for the 30 stocks listed in the Dow Jones Industrial Average.

7	4	6	8	4	9
4	2	2	4	6	4
5	6	5	3	8	4
9	6	2	9	7	8
4	3	9	4	6	7

a. Construct a frequency distribution, relative frequency distribution, cumulative frequency distribution and relative cumulative frequency distribution using classes of 2 up to 4, 4 up to 6, 6 up to 8, and 8 up to 10.

b. Construct a histogram that summarizes the data.

c. What percentage of the stocks in the Dow Jones Industrial Average received a sentiment rating less than 8?

d. What percentage of the stocks in the Dow Jones Industrial Average received a sentiment rating of 6 or more?

© 2014 by McGraw-Hill Education. This is proprietary material solely for authorized instructor use. Not authorized for sale or distribution in any manner. This document may not be copied, scanned, duplicated, forwarded, distributed, or posted on a website, in whole or part.

95. The accompanying cumulative relative frequency distribution shows a summary of the scores from an Algebra II exam at a local high school. Twenty students took the exam.

Class	Cumulative Relative Frequency
51–60	0.05
61–70	0.20
71–80	0.45
81–90	0.80
91–100	1.00

a. Construct the relative frequency distribution. What proportion of students scored between 81 and 90?

b. Construct the frequency distribution. How many students scored between 71 and 80?

c. Construct an ogive. What is the approximate percentage of students that scored less than 85?

© 2014 by McGraw-Hill Education. This is proprietary material solely for authorized instructor use. Not authorized for sale or distribution in any manner. This document may not be copied, scanned, duplicated, forwarded, distributed, or posted on a website, in whole or part.

96. The dividend yields of the stocks in an investor's portfolio are shown in the following cumulative relative frequency distribution.

Dividend Yield	Cumulative Relative Frequency
0% up to 2%	0.55
2% up to 4%	0.85
4% up to 6%	0.90
6% up to 8%	0.96
8% up to 10%	1

a. Construct an ogive.

b. Approximately what percent of the stocks had a dividend yield of 3% or larger?

97. Construct a stem-and-leaf diagram with the following data set:

3.2	1.3	2.1	2.4	4.3	3.1	3.2	1.1	1.4	2.5
2.4	2.9	3.8	1.7	2.3	1.2	3.2	1.4	1.5	2.6

Is the distribution symmetric?

© 2014 by McGraw-Hill Education. This is proprietary material solely for authorized instructor use. Not authorized for sale or distribution in any manner. This document may not be copied, scanned, duplicated, forwarded, distributed, or posted on a website, in whole or part.

98. Construct a stem-and-leaf diagram for the following data set:

74	75	63	62	56	79	58	79	53	49
78	69	74	72	53	72	64	65	67	77

Is the distribution symmetric?

99. The following table shows average wind speeds (in miles per hour) during 15 major fires in California.

44	55	22
32	29	24
47	33	32
27	58	39
38	51	41

Construct a stem-and-leaf diagram. Were most of these storms fueled by 45+ mile-per-hour winds? Explain.

© 2014 by McGraw-Hill Education. This is proprietary material solely for authorized instructor use. Not authorized for sale or distribution in any manner. This document may not be copied, scanned, duplicated, forwarded, distributed, or posted on a website, in whole or part.

100. The following table shows the prices (in $1,000s) of the last 15 trucks sold at a Toyota dealership.

32	21	26
33	23	24
31	22	17
25	18	23
22	19	35

Construct a stem-and-leaf diagram. Given this diagram, estimate the price that a potential buyer would likely pay for a Toyota truck.

101. The following data represent the ages of patients in the cardiac section of the local hospital. Construct a stem-and-leaf diagram. Comment on whether or not the distribution is symmetric.

48, 53, 60, 61, 62, 63, 70, 70, 72, 77, 78, 79, 80, 82, 87, 88, 90

© 2014 by McGraw-Hill Education. This is proprietary material solely for authorized instructor use. Not authorized for sale or distribution in any manner. This document may not be copied, scanned, duplicated, forwarded, distributed, or posted on a website, in whole or part.

102. A high school football league recorded the average points scored per game, as well as the winning percentage, for the 10 teams in the league.

Points per Game	Winning Percentage
24	88%
21	66%
27	78%
13	28%
16	32%
18	52%
15	30%
17	44%
19	32%
22	50%

Construct a scatterplot. Does scoring more points appear to be associated with a higher winning percentage?

© 2014 by McGraw-Hill Education. This is proprietary material solely for authorized instructor use. Not authorized for sale or distribution in any manner. This document may not be copied, scanned, duplicated, forwarded, distributed, or posted on a website, in whole or part.

103. A statistics instructor computes the grade and percentage of classes that each of his students attends. Construct a scatterplot from the data displayed next. Does a relationship exist between attendance and grade?

Attendance	47	60	75	86	95	98	100
Grade	58	72	85	84	90	97	92

© 2014 by McGraw-Hill Education. This is proprietary material solely for authorized instructor use. Not authorized for sale or distribution in any manner. This document may not be copied, scanned, duplicated, forwarded, distributed, or posted on a website, in whole or part.

Chapter 02 Tabular and Graphical Methods Answer Key

True / False Questions

1. A frequency distribution for qualitative data groups these data into classes called intervals and records the total number of observations in each class.

   FALSE

   A frequency distribution for qualitative data groups these data into categories and records the number of observations that fall into each category.

AACSB: Analytic
Blooms: Remember
Difficulty: 1 Easy
Learning Objective: 02-01 Summarize qualitative data by forming frequency distributions.
Topic: Summarizing Qualitative Data

2. The relative frequency of a category is calculated by dividing the category's frequency by the total number of observations.

   TRUE

AACSB: Analytic
Blooms: Remember
Difficulty: 1 Easy
Learning Objective: 02-01 Summarize qualitative data by forming frequency distributions.
Topic: Summarizing Qualitative Data

© 2014 by McGraw-Hill Education. This is proprietary material solely for authorized instructor use. Not authorized for sale or distribution in any manner. This document may not be copied, scanned, duplicated, forwarded, distributed, or posted on a website, in whole or part.

3. The percent frequency of a category equals the frequency of the category multiplied by 100%.

FALSE

The percent frequency of a category equals the relative frequency of the category multiplied by 100%.

AACSB: Analytic
Blooms: Remember
Difficulty: 2 Medium
Learning Objective: 02-01 Summarize qualitative data by forming frequency distributions.
Topic: Summarizing Qualitative Data

4. A pie chart is a segmented circle that portrays the categories and relative sizes of some quantitative variable.

FALSE

A pie chart is a segmented circle whose segments portray the relative (or percent) frequencies of the categories of some qualitative variable.

AACSB: Analytic
Blooms: Remember
Difficulty: 2 Medium
Learning Objective: 02-02 Construct and interpret pie charts and bar charts.
Topic: Summarizing Qualitative Data

5. A bar chart depicts the frequency or relative frequency of each category of qualitative data as a bar rising vertically from the horizontal axis. It is also acceptable for the bar to extend horizontally from the vertical axis.

TRUE

AACSB: Analytic
Blooms: Remember
Difficulty: 1 Easy
Learning Objective: 02-02 Construct and interpret pie charts and bar charts.
Topic: Summarizing Qualitative Data

© 2014 by McGraw-Hill Education. This is proprietary material solely for authorized instructor use. Not authorized for sale or distribution in any manner. This document may not be copied, scanned, duplicated, forwarded, distributed, or posted on a website, in whole or part.

6. A bar chart may be displayed horizontally.

TRUE

AACSB: Technology
Blooms: Analyze
Difficulty: 2 Medium
Learning Objective: 02-02 Construct and interpret pie charts and bar charts.
Topic: Summarizing Qualitative Data

7. To approximate the width of a class in the creation of a bar chart, we may use this formula:

$$\frac{\text{Maximum value} - \text{Minimum value}}{\text{Number of classes}}.$$

FALSE

This formula is used when we construct a frequency distribution or a histogram for quantitative data.

AACSB: Analytic
Blooms: Remember
Difficulty: 2 Medium
Learning Objective: 02-03 Summarize quantitative data by forming frequency distributions.
Topic: Summarizing Quantitative Data

8. For quantitative data, a cumulative frequency distribution records the number of observations that fall below the upper limit of each class.

TRUE

AACSB: Analytic
Blooms: Remember
Difficulty: 2 Medium
Learning Objective: 02-03 Summarize quantitative data by forming frequency distributions.
Topic: Summarizing Quantitative Data

© 2014 by McGraw-Hill Education. This is proprietary material solely for authorized instructor use. Not authorized for sale or distribution in any manner. This document may not be copied, scanned, duplicated, forwarded, distributed, or posted on a website, in whole or part.

9. For quantitative data, a cumulative relative frequency distribution records the proportion (fraction) of values that fall below the upper limit of each class.

TRUE

AACSB: Analytic
Blooms: Remember
Difficulty: 2 Medium
Learning Objective: 02-03 Summarize quantitative data by forming frequency distributions.
Topic: Summarizing Quantitative Data

10. A histogram is a series of rectangles where the width and height of each rectangle represent the frequency (or relative frequency) and the width of the class, respectively.

FALSE

A histogram is a series of rectangles where the width and height of each rectangle represent the class width and frequency (or relative frequency) of the class, respectively.

AACSB: Analytic
Blooms: Remember
Difficulty: 2 Medium
Learning Objective: 02-04 Construct and interpret histograms; polygons; and ogives.
Topic: Summarizing Quantitative Data

11. A polygon connects a series of neighboring points where each point represents the midpoint of a particular class and its associated frequency or relative frequency.

TRUE

AACSB: Analytic
Blooms: Remember
Difficulty: 1 Easy
Learning Objective: 02-04 Construct and interpret histograms; polygons; and ogives.
Topic: Summarizing Quantitative Data

© 2014 by McGraw-Hill Education. This is proprietary material solely for authorized instructor use. Not authorized for sale or distribution in any manner. This document may not be copied, scanned, duplicated, forwarded, distributed, or posted on a website, in whole or part.

12. An ogive is a graph that plots the cumulative frequency (or the cumulative relative frequency) of each class above the lower limit of the corresponding class.

FALSE

An ogive is a graph that plots the cumulative frequency (or the cumulative relative frequency) of each class against the upper limit of the corresponding class.

AACSB: Analytic
Blooms: Remember
Difficulty: 2 Medium
Learning Objective: 02-04 Construct and interpret histograms; polygons; and ogives.
Topic: Summarizing Quantitative Data

13. A stem-and-leaf diagram is useful in that it gives an overall picture of where quantitative data are centered and how the data are dispersed from the center.

TRUE

AACSB: Analytic
Blooms: Remember
Difficulty: 1 Easy
Learning Objective: 02-05 Construct and interpret a stem-and-leaf diagram.
Topic: Stem-and-Leaf Diagrams

14. A scatterplot is a graphical tool that helps determine whether or not two quantitative variables are related.

TRUE

AACSB: Analytic
Blooms: Remember
Difficulty: 1 Easy
Learning Objective: 02-06 Construct and interpret a scatterplot.
Topic: Scatterplots

© 2014 by McGraw-Hill Education. This is proprietary material solely for authorized instructor use. Not authorized for sale or distribution in any manner. This document may not be copied, scanned, duplicated, forwarded, distributed, or posted on a website, in whole or part.

15. When constructing a scatterplot for two quantitative variables, we usually refer to one variable as *x* and another one as *y*. Typically, we graph *x* on the vertical axis and *y* on the horizontal axis.

FALSE

When constructing a scatterplot for two quantitative variables, we usually refer to one variable as *x* and another one as *y*. Typically, we graph *x* on the horizontal axis and *y* on the vertical axis.

AACSB: Analytic
Blooms: Remember
Difficulty: 2 Medium
Learning Objective: 02-06 Construct and interpret a scatterplot.
Topic: Scatterplots

Multiple Choice Questions

16. Frequency distributions may be used to describe which of the following types of data?

A. Nominal and ordinal data only
B. Nominal and interval data only
C. Nominal, ordinal, and interval data only
D. Nominal, ordinal, interval, and ratio data

AACSB: Analytic
Blooms: Understand
Difficulty: 2 Medium
Learning Objective: 02-03 Summarize quantitative data by forming frequency distributions.
Topic: Summarizing Quantitative Data

© 2014 by McGraw-Hill Education. This is proprietary material solely for authorized instructor use. Not authorized for sale or distribution in any manner. This document may not be copied, scanned, duplicated, forwarded, distributed, or posted on a website, in whole or part.

17. In order to summarize qualitative data, a useful tool is a _____.

A. histogram
B. frequency distribution
C. stem-and-leaf diagram
D. All of the Answers

Histograms and stem-and-leaf diagrams describe quantitative data.

AACSB: Analytic
Blooms: Understand
Difficulty: 2 Medium
Learning Objective: 02-01 Summarize qualitative data by forming frequency distributions.
Topic: Summarizing Qualitative Data

18. For both qualitative and quantitative data, what is the difference between the relative frequency and the percent frequency?

A. The relative frequency equals the percent frequency multiplied by 100.
B. The percent frequency equals the relative frequency multiplied by 100.
C. As opposed to the relative frequency, the percent frequency is divided by the number of observations in the data set.
D. As opposed to the percent frequency, the relative frequency is divided by the number of observations in the data set.

AACSB: Analytic
Blooms: Understand
Difficulty: 2 Medium
Learning Objective: 02-01 Summarize qualitative data by forming frequency distributions.
Topic: Summarizing Qualitative Data

© 2014 by McGraw-Hill Education. This is proprietary material solely for authorized instructor use. Not authorized for sale or distribution in any manner. This document may not be copied, scanned, duplicated, forwarded, distributed, or posted on a website, in whole or part.

19. For which of the following data sets will a pie chart be *most* useful?

A. Heights of high school freshmen
B. Ambient temperatures in the U.S. Capitol Building
C. Percentage of net sales by product for Lenovo in 2011
D. Growth rates of firms in a particular industry

Only Percentage of net sales by product for Lenovo in 2011 looks at multiple categories of a single qualitative variable, in which the percentage of net sales by product may be meaningfully displayed.

AACSB: Analytic
Blooms: Apply
Difficulty: 2 Medium
Learning Objective: 02-02 Construct and interpret pie charts and bar charts.
Topic: Summarizing Qualitative Data

© 2014 by McGraw-Hill Education. This is proprietary material solely for authorized instructor use. Not authorized for sale or distribution in any manner. This document may not be copied, scanned, duplicated, forwarded, distributed, or posted on a website, in whole or part.

20. Exhibit 2-1.

An auto parts chain asked customers to complete a survey rating the chain's customer service as average, above average, or below average. The following shows the results from the survey:

Average	Below Average	Average
Above Average	Above Average	Above Average
Below Average	Average	Average
Below Average	Average	Below Average
Below Average	Below Average	Below Average

Refer to Exhibit 2-1. The proportion of customers that felt the customer service was average is *closest* to _____.

A. 0.20
B. 0.33
C. 0.46
D. 0.53

Five of the 15 customers responded with a rating of Average. Thus, 5/15 = 0.33.

Distractors: Wrong answers include the frequencies in the preceding class and the frequency in the relevant class.

AACSB: Analytic
Blooms: Apply
Difficulty: 1 Easy
Learning Objective: 02-01 Summarize qualitative data by forming frequency distributions.
Topic: Summarizing Qualitative Data

© 2014 by McGraw-Hill Education. This is proprietary material solely for authorized instructor use. Not authorized for sale or distribution in any manner. This document may not be copied, scanned, duplicated, forwarded, distributed, or posted on a website, in whole or part.

21. Exhibit 2-1.

An auto parts chain asked customers to complete a survey rating the chain's customer service as average, above average, or below average. The following shows the results from the survey:

Average	Below Average	Average
Above Average	Above Average	Above Average
Below Average	Average	Average
Below Average	Average	Below Average
Below Average	Below Average	Below Average

Refer to Exhibit 2-1. A rating of Average or Above Average accounted for what number of responses to the survey?

A. 3
B. 7
C. 8
D. 10

Five of the customers responded with a rating of Average, while 3 responded with a rating of Above Average. Thus, 5 + 3 = 8.

Distractors: Wrong answers include the frequencies in the preceding category and the frequency in the relevant category.

AACSB: Analytic
Blooms: Apply
Difficulty: 1 Easy
Learning Objective: 02-01 Summarize qualitative data by forming frequency distributions.
Topic: Summarizing Qualitative Data

© 2014 by McGraw-Hill Education. This is proprietary material solely for authorized instructor use. Not authorized for sale or distribution in any manner. This document may not be copied, scanned, duplicated, forwarded, distributed, or posted on a website, in whole or part.

22. Exhibit 2-2.

The following is a list of five of the world's busiest airports by passenger traffic for 2010.

Name	Location	# of Passengers (in millions)
Hartsfield-Jackson	Atlanta, Georgia, United States	89
Capital International	Beijing, China	74
London Heathrow	London, United Kingdom	67
O'Hare	Chicago, Illinois, United States	66
Tokyo	Tokyo, Japan	64

Refer to Exhibit 2-2. The percentage of passenger traffic in the five busiest airports that occurred in Asia is *closest* to _____.

A. 18%
B. 21%
C. 25%
D. 38%

74 million passengers flew out of Beijing, 64 million passengers flew out of Tokyo, and there were a total of 360 million passengers: (74 + 64)/360 = 38.33%.

Distractors: Wrong answers include the percent frequencies for Tokyo, China, and Atlanta.

AACSB: Analytic
Blooms: Apply
Difficulty: 1 Easy
Learning Objective: 02-01 Summarize qualitative data by forming frequency distributions.
Topic: Summarizing Qualitative Data

© 2014 by McGraw-Hill Education. This is proprietary material solely for authorized instructor use. Not authorized for sale or distribution in any manner. This document may not be copied, scanned, duplicated, forwarded, distributed, or posted on a website, in whole or part.

23. Exhibit 2-2.

The following is a list of five of the world's busiest airports by passenger traffic for 2010.

Name	Location	# of Passengers (in millions)
Hartsfield-Jackson	Atlanta, Georgia, United States	89
Capital International	Beijing, China	74
London Heathrow	London, United Kingdom	67
O'Hare	Chicago, Illinois, United States	66
Tokyo	Tokyo, Japan	64

Refer to Exhibit 2-2. How many more millions of passengers flew out of Atlanta than flew out of Chicago?

A. 13
B. 21
C. 23
D. 25

89 million passengers flew out of Atlanta and 66 million passengers flew out of Chicago: 89 - 66 = 23 million.

Distractors: Wrong answers include the differences between Atlanta and other cities.

AACSB: Analytic
Blooms: Apply
Difficulty: 1 Easy
Learning Objective: 02-01 Summarize qualitative data by forming frequency distributions.
Topic: Summarizing Qualitative Data

© 2014 by McGraw-Hill Education. This is proprietary material solely for authorized instructor use. Not authorized for sale or distribution in any manner. This document may not be copied, scanned, duplicated, forwarded, distributed, or posted on a website, in whole or part.

24. Exhibit 2-3.

A city in California spent six million dollars repairing damage to its public buildings in 2010. The following table shows the categories where the money was directed.

Cause	Percent
Termites	22%
Water Damage	6%
Mold	12%
Earthquake	27%
Other	33%

Refer to Exhibit 2-3. How much did the city spend to fix damage caused by mold?

A. $360,000
B. $720,000
C. $1,440,000
D. $1,800,000

Six million dollars was spent in total and 12% of the six million was spent on mold: $6,000,000 × 0.12 = $720,000.

Distractors: Wrong answers include the costs for the other categories.

AACSB: Analytic
Blooms: Apply
Difficulty: 1 Easy
Learning Objective: 02-01 Summarize qualitative data by forming frequency distributions.
Topic: Summarizing Qualitative Data

© 2014 by McGraw-Hill Education. This is proprietary material solely for authorized instructor use. Not authorized for sale or distribution in any manner. This document may not be copied, scanned, duplicated, forwarded, distributed, or posted on a website, in whole or part.

25. Exhibit 2-3.

A city in California spent six million dollars repairing damage to its public buildings in 2010. The following table shows the categories where the money was directed.

Cause	Percent
Termites	22%
Water Damage	6%
Mold	12%
Earthquake	27%
Other	33%

Refer to Exhibit 2-3. How much more did the city spend to fix damage caused by termites compared to the damage caused by water?

A. $360,000
B. $720,000
C. $960,000
D. $1,320,000

The city spent 22% on termite damage and 6% on water damage. The difference is 16%. The total dollar value spent on the difference is 16% of six million—that is, $6,000,000 × 0.16 = $960,000.

Distractors: Wrong answers include the costs for the difference between other categories.

AACSB: Analytic
Blooms: Apply
Difficulty: 2 Medium
Learning Objective: 02-01 Summarize qualitative data by forming frequency distributions.
Topic: Summarizing Qualitative Data

© 2014 by McGraw-Hill Education. This is proprietary material solely for authorized instructor use. Not authorized for sale or distribution in any manner. This document may not be copied, scanned, duplicated, forwarded, distributed, or posted on a website, in whole or part.

26. Exhibit 2-4.

Students in Professor Smith's Business Statistics course have evaluated the overall effectiveness of the professor's instruction on a five-point scale, where a score of 1 indicates very poor performance and a score of 5 indicates outstanding performance. The raw scores are displayed in the accompanying table:

1	4	4	5	5	3	4	3	4	1
5	5	4	4	2	3	3	2	3	3
4	5	5	5	5	3	2	3	3	2

Refer to Exhibit 2-4. What is the most common score given in the evaluations?

A. 2
B. 3
C. 4
D. 5

Three occurred nine times and the second most frequent number was five with eight occurrences.

AACSB: Analytic
Blooms: Apply
Difficulty: 1 Easy
Learning Objective: 02-01 Summarize qualitative data by forming frequency distributions.
Topic: Summarizing Qualitative Data

© 2014 by McGraw-Hill Education. This is proprietary material solely for authorized instructor use. Not authorized for sale or distribution in any manner. This document may not be copied, scanned, duplicated, forwarded, distributed, or posted on a website, in whole or part.

27. Exhibit 2-4.

Students in Professor Smith's Business Statistics course have evaluated the overall effectiveness of the professor's instruction on a five-point scale, where a score of 1 indicates very poor performance and a score of 5 indicates outstanding performance. The raw scores are displayed in the accompanying table:

1	4	4	5	5	3	4	3	4	1
5	5	4	4	2	3	3	2	3	3
4	5	5	5	5	3	2	3	3	2

Refer to Exhibit 2-4. What percentage of students gave Professor Smith an evaluation higher than 3?

A. 20%
B. 30%
C. 50%
D. 80%

Fifteen of the 30 students, or 50%, gave an evaluation of 4 or 5.

Distractors: Wrong answers include the proportion of students who gave an evaluation of less than 3, exactly 3, and 3 or greater.

AACSB: Analytic
Blooms: Apply
Difficulty: 2 Medium
Learning Objective: 02-01 Summarize qualitative data by forming frequency distributions.
Topic: Summarizing Qualitative Data

© 2014 by McGraw-Hill Education. This is proprietary material solely for authorized instructor use. Not authorized for sale or distribution in any manner. This document may not be copied, scanned, duplicated, forwarded, distributed, or posted on a website, in whole or part.

28. Exhibit 2-4.

Students in Professor Smith's Business Statistics course have evaluated the overall effectiveness of the professor's instruction on a five-point scale, where a score of 1 indicates very poor performance and a score of 5 indicates outstanding performance. The raw scores are displayed in the accompanying table:

1	4	4	5	5	3	4	3	4	1
5	5	4	4	2	3	3	2	3	3
4	5	5	5	5	3	2	3	3	2

Refer to Exhibit 2-4. What percentage of students gave Professor Smith an evaluation of 2 or less?

A. 6.7%
B. 13.3%
C. 20%
D. 80%

Six of the 30 students, or 20%, gave an evaluation of 1 or 2.

Distractors: Wrong answers include the proportion who gave exactly 2, less than 2, and more than 2.

AACSB: Analytic
Blooms: Apply
Difficulty: 2 Medium
Learning Objective: 02-01 Summarize qualitative data by forming frequency distributions.
Topic: Summarizing Qualitative Data

© 2014 by McGraw-Hill Education. This is proprietary material solely for authorized instructor use. Not authorized for sale or distribution in any manner. This document may not be copied, scanned, duplicated, forwarded, distributed, or posted on a website, in whole or part.

29. Exhibit 2-4.

Students in Professor Smith's Business Statistics course have evaluated the overall effectiveness of the professor's instruction on a five-point scale, where a score of 1 indicates very poor performance and a score of 5 indicates outstanding performance. The raw scores are displayed in the accompanying table:

1	4	4	5	5	3	4	3	4	1
5	5	4	4	2	3	3	2	3	3
4	5	5	5	5	3	2	3	3	2

Refer to Exhibit 2-4. What is the relative frequency of the students who gave Professor Smith an evaluation of 3?

A. 0.3
B. 0.5
C. 9
D. 15

Nine of the 30 students gave Professor Smith a 3. The relative frequency is thus 9/30 = 0.3.

Distractors: Wrong answers include the cumulative frequency, the cumulative relative frequency, and the frequency of students who evaluated Professor Smith as a 3.

AACSB: Analytic
Blooms: Remember
Difficulty: 2 Medium
Learning Objective: 02-01 Summarize qualitative data by forming frequency distributions.
Topic: Summarizing Qualitative Data

© 2014 by McGraw-Hill Education. This is proprietary material solely for authorized instructor use. Not authorized for sale or distribution in any manner. This document may not be copied, scanned, duplicated, forwarded, distributed, or posted on a website, in whole or part.

30.

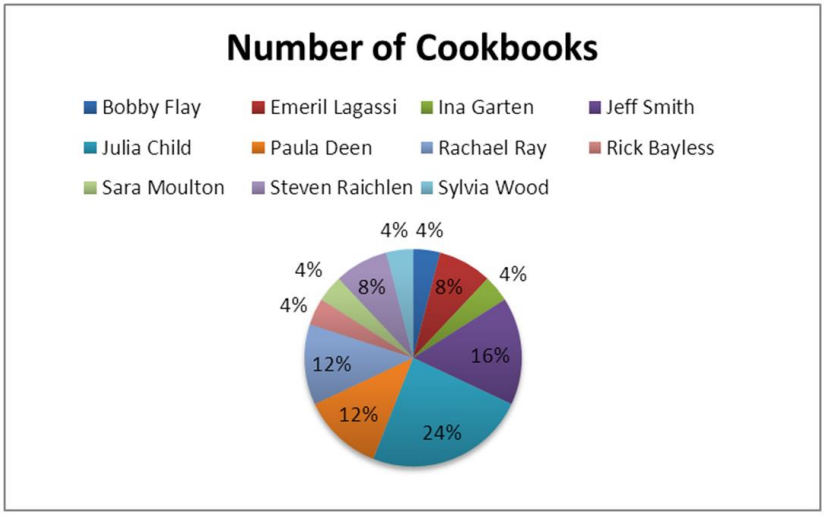

In the following pie chart representing a collection of cookbooks, which author has more titles?

A. Jeff Smith

B. Julia Child

C. Rachael Ray

D. Paula Deen

The color corresponding to Julia Child has the largest segment in the pie chart.

AACSB: Analytic
Blooms: Apply
Difficulty: 1 Easy
Learning Objective: 02-02 Construct and interpret pie charts and bar charts.
Topic: Summarizing Qualitative Data

© 2014 by McGraw-Hill Education. This is proprietary material solely for authorized instructor use. Not authorized for sale or distribution in any manner. This document may not be copied, scanned, duplicated, forwarded, distributed, or posted on a website, in whole or part.

31.

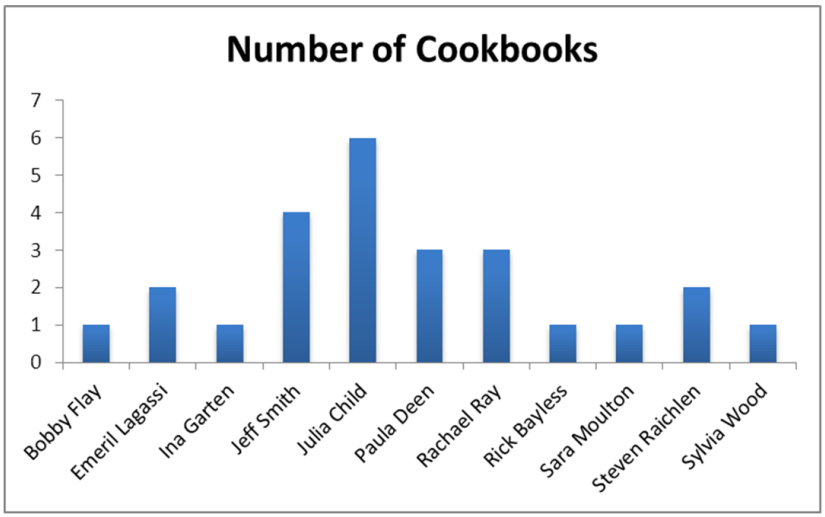

The accompanying chart shows the numbers of books written by each author in a collection of cookbooks. What type of chart is this?

A. Bar chart for qualitative data
B. Bar chart for quantitative data
C. Frequency histogram for qualitative data
D. Frequency histogram for quantitative data

The data are qualitative and the chart is a bar chart.

AACSB: Analytic
Blooms: Remember
Difficulty: 1 Easy
Learning Objective: 02-02 Construct and interpret pie charts and bar charts.
Topic: Summarizing Qualitative Data

© 2014 by McGraw-Hill Education. This is proprietary material solely for authorized instructor use. Not authorized for sale or distribution in any manner. This document may not be copied, scanned, duplicated, forwarded, distributed, or posted on a website, in whole or part.

32.

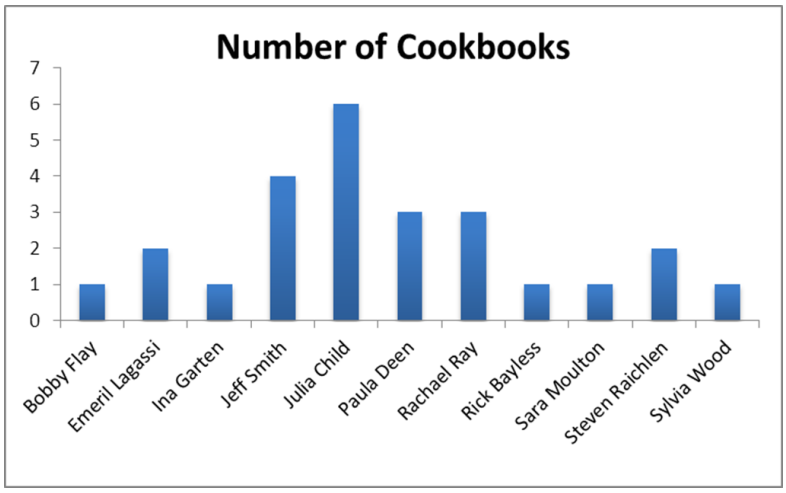

The accompanying chart shows the number of books written by each author in a collection of cookbooks. What type of data is being represented?

A. Quantitative, ordinal
B. Quantitative, ratio
C. Qualitative, nominal
D. Qualitative, ordinal

The data are qualitative and nominal (no ordering is present in the categories).

AACSB: Analytic
Blooms: Apply
Difficulty: 2 Medium
Learning Objective: 02-02 Construct and interpret pie charts and bar charts.
Topic: Summarizing Qualitative Data

© 2014 by McGraw-Hill Education. This is proprietary material solely for authorized instructor use. Not authorized for sale or distribution in any manner. This document may not be copied, scanned, duplicated, forwarded, distributed, or posted on a website, in whole or part.

33. Horizontal bar charts are constructed by placing:

A. each category on the vertical axis and the appropriate range of values on the horizontal axis.
B. each category on the horizontal axis and the appropriate range of values on the vertical axis.
C. each interval of values on the vertical axis and the appropriate range of values on the horizontal axis.
D. None of the Answers.

The category is on the vertical axis and the range of values is on the horizontal axis.

AACSB: Analytic
Blooms: Apply
Difficulty: 2 Medium
Learning Objective: 02-02 Construct and interpret pie charts and bar charts.
Topic: Summarizing Qualitative Data

34. When constructing a frequency distribution for quantitative data, it is important to remember that _____.

A. classes are mutually exclusive
B. classes are collectively exhaustive
C. the total number of classes usually ranges from 5 to 20
D. All of the Answers

AACSB: Analytic
Blooms: Remember
Difficulty: 2 Medium
Learning Objective: 02-03 Summarize quantitative data by forming frequency distributions.
Topic: Summarizing Quantitative Data

© 2014 by McGraw-Hill Education. This is proprietary material solely for authorized instructor use. Not authorized for sale or distribution in any manner. This document may not be copied, scanned, duplicated, forwarded, distributed, or posted on a website, in whole or part.

35. Which of the following best describes a frequency distribution for qualitative data?

A. It groups data into histograms and records the proportion (fraction) of observations in each histogram.
B. It groups data into categories and records the number of observations in each category.
C. It groups data into intervals called classes and records the proportion (fraction) of observations in each class.
D. It groups data into intervals called classes and records the number of observations in each class.

AACSB: Analytic
Blooms: Remember
Difficulty: 2 Medium
Learning Objective: 02-01 Summarize qualitative data by forming frequency distributions.
Topic: Summarizing Qualitative Data

36. What graphical tool is *best* used to display the relative frequency of grouped quantitative data?

A. Ogive
B. Pie chart
C. Bar chart
D. Histogram

Histograms are used to display the relative frequency of quantitative data. An ogive is used to display the cumulative frequency, while the bar chart and pie chart display qualitative data.

AACSB: Analytic
Blooms: Remember
Difficulty: 1 Easy
Learning Objective: 02-04 Construct and interpret histograms; polygons; and ogives.
Topic: Summarizing Quantitative Data

© 2014 by McGraw-Hill Education. This is proprietary material solely for authorized instructor use. Not authorized for sale or distribution in any manner. This document may not be copied, scanned, duplicated, forwarded, distributed, or posted on a website, in whole or part.

37. Exhibit 2-5.

The following data represent scores on a pop quiz in a statistics section:

45	66	74	72
62	44	55	70
33	82	56	56
84	16	16	47
32	32	17	37

Refer to Exhibit 2-5. Suppose the data on quiz scores will be grouped into five classes. The width of the classes for a frequency distribution or histogram is *closest* to _____.

A. 10
B. 12
C. 14
D. 16

Class width = (Max - Min)/(# of classes) = (84 - 16)/5 = 13.6 ≈ 14 (We always round up.)

AACSB: Analytic
Blooms: Apply
Difficulty: 1 Easy
Learning Objective: 02-03 Summarize quantitative data by forming frequency distributions.
Topic: Summarizing Quantitative Data

© 2014 by McGraw-Hill Education. This is proprietary material solely for authorized instructor use. Not authorized for sale or distribution in any manner. This document may not be copied, scanned, duplicated, forwarded, distributed, or posted on a website, in whole or part.

38. Exhibit 2-5.

The following data represent scores on a pop quiz in a statistics section:

45	66	74	72
62	44	55	70
33	82	56	56
84	16	16	47
32	32	17	37

Refer to Exhibit 2-5. Suppose the data are grouped into 5 classes, and one of them will be "30 up to 44"—that is, $\{x, 30 \leq x < 44\}$. The frequency of this class is _____.

A. 0.20
B. 0.25
C. 4
D. 5

There are four data values that are at least 30 but less than 44. They are 32, 32, 33, and 37.

AACSB: Analytic
Blooms: Apply
Difficulty: 2 Medium
Learning Objective: 02-03 Summarize quantitative data by forming frequency distributions.
Topic: Summarizing Quantitative Data

© 2014 by McGraw-Hill Education. This is proprietary material solely for authorized instructor use. Not authorized for sale or distribution in any manner. This document may not be copied, scanned, duplicated, forwarded, distributed, or posted on a website, in whole or part.

39. Exhibit 2-5.

The following data represent scores on a pop quiz in a statistics section:

45	66	74	72
62	44	55	70
33	82	56	56
84	16	16	47
32	32	17	37

Refer to Exhibit 2-5. Suppose the data are grouped into five classes, and one of them will be "30 up to 44"—that is, $\{x, 30 \leq x < 44\}$. The relative frequency of this class is _____.

A. 0.20
B. 0.25
C. 4
D. 5

There are four data values that are at least 30 but less than 44. They are 32, 32, 33, and 37. So the relative frequency is 4/20 = 0.20.

AACSB: Analytic
Blooms: Apply
Difficulty: 2 Medium
Learning Objective: 02-03 Summarize quantitative data by forming frequency distributions.
Topic: Summarizing Quantitative Data

© 2014 by McGraw-Hill Education. This is proprietary material solely for authorized instructor use. Not authorized for sale or distribution in any manner. This document may not be copied, scanned, duplicated, forwarded, distributed, or posted on a website, in whole or part.

40. Exhibit 2-6.

The following data represent the recent sales price (in $1,000s) of 24 homes in a midwestern city.

187	125	165	170
230	139	195	229
239	135	188	210
228	172	127	139
122	181	196	237
115	199	170	239

Refer to Exhibit 2-6. Suppose the data on house prices will be grouped into five classes. The width of the classes for a frequency distribution or histogram is *closest* to _____.

A. 15
B. 20
C. 25
D. 30

Width of class = (max value - min value)/(# of classes)
Width = (239 - 115)/5 = 24.8; so round up to 25.

AACSB: Analytic
Blooms: Apply
Difficulty: 2 Medium
Learning Objective: 02-03 Summarize quantitative data by forming frequency distributions.
Topic: Summarizing Quantitative Data

© 2014 by McGraw-Hill Education. This is proprietary material solely for authorized instructor use. Not authorized for sale or distribution in any manner. This document may not be copied, scanned, duplicated, forwarded, distributed, or posted on a website, in whole or part.

41. Exhibit 2-6.

The following data represent the recent sales price (in $1,000s) of 24 homes in a midwestern city.

187	125	165	170
230	139	195	229
239	135	188	210
228	172	127	139
122	181	196	237
115	199	170	239

Refer to Exhibit 2-6. Suppose the data are grouped into five classes, and one of them will be "115 up to 140"— that is, $\{x, 115 \leq x < 140\}$. The relative frequency of this class is _____.

A. 6/24
B. 7/24
C. 6
D. 7

There are seven data values that are at least 115 but less than 140. They are 115, 122, 125, 127, 135, 139, and 139. So the relative frequency of this class is 7/24.

AACSB: Analytic
Blooms: Apply
Difficulty: 2 Medium
Learning Objective: 02-03 Summarize quantitative data by forming frequency distributions.
Topic: Summarizing Quantitative Data

© 2014 by McGraw-Hill Education. This is proprietary material solely for authorized instructor use. Not authorized for sale or distribution in any manner. This document may not be copied, scanned, duplicated, forwarded, distributed, or posted on a website, in whole or part.

42. Exhibit 2-6.

The following data represent the recent sales price (in $1,000s) of 24 homes in a midwestern city.

187	125	165	170
230	139	195	229
239	135	188	210
228	172	127	139
122	181	196	237
115	199	170	239

Refer to Exhibit 2-6. Suppose the data are grouped into five classes, and one of them will be "165 up to 190"— that is, $\{x, 165 \leq x < 190\}$. The frequency of this class is _____.

A. 6/24
B. 7/24
C. 6
D. 7

There are seven data values that are at least 165 but less than 190. They are 165, 170, 170, 172, 181, 187, and 188.

AACSB: Analytic
Blooms: Apply
Difficulty: 2 Medium
Learning Objective: 02-03 Summarize quantitative data by forming frequency distributions.
Topic: Summarizing Quantitative Data

© 2014 by McGraw-Hill Education. This is proprietary material solely for authorized instructor use. Not authorized for sale or distribution in any manner. This document may not be copied, scanned, duplicated, forwarded, distributed, or posted on a website, in whole or part.

43. Exhibit 2-7.

Thirty students at Eastside High School took the SAT on the same Saturday. Their raw scores are given next.

1450	1620	1800	1740	1650	1710	1900	1910	1950	1820
1800	2010	1780	1840	1490	1590	2350	2260	1870	1530
1620	1480	2390	1640	1830	1950	2000	1830	1980	2190

Refer to Exhibit 2-7. Consider a frequency distribution of the data that groups the data in classes of 1400 up to 1600, 1600 up to 1800, 1800 up to 2000, and so on. How many students scored at least 1800 but less than 2000?

A. 3
B. 7
C. 12
D. 18

12 students are in the 1800 up to 2000 class.

AACSB: Analytic
Blooms: Remember
Difficulty: 1 Easy
Learning Objective: 02-03 Summarize quantitative data by forming frequency distributions.
Topic: Summarizing Quantitative Data

© 2014 by McGraw-Hill Education. This is proprietary material solely for authorized instructor use. Not authorized for sale or distribution in any manner. This document may not be copied, scanned, duplicated, forwarded, distributed, or posted on a website, in whole or part.

44. Exhibit 2-7.

Thirty students at Eastside High School took the SAT on the same Saturday. Their raw scores are given next.

1450	1620	1800	1740	1650	1710	1900	1910	1950	1820
1800	2010	1780	1840	1490	1590	2350	2260	1870	1530
1620	1480	2390	1640	1830	1950	2000	1830	1980	2190

Refer to Exhibit 2-7. Consider a frequency distribution of the data that groups the data in classes of 1400 up to 1600, 1600 up to 1800, 1800 up to 2000, and so on. What percent of students scored less than 2200?

A. 10%
B. 20%
C. 80%
D. 90%

Twenty-seven of the 30 students, or 90%, scored less than 2200.

Distractors: Wrong answers include the percentage of students that scored less than 2000, and the percentage of students that scored more than 2200.

AACSB: Analytic
Blooms: Apply
Difficulty: 3 Hard
Learning Objective: 02-03 Summarize quantitative data by forming frequency distributions.
Topic: Summarizing Quantitative Data

© 2014 by McGraw-Hill Education. This is proprietary material solely for authorized instructor use. Not authorized for sale or distribution in any manner. This document may not be copied, scanned, duplicated, forwarded, distributed, or posted on a website, in whole or part.

45. Exhibit 2-7.

Thirty students at Eastside High School took the SAT on the same Saturday. Their raw scores are given next.

1450	1620	1800	1740	1650	1710	1900	1910	1950	1820
1800	2010	1780	1840	1490	1590	2350	2260	1870	1530
1620	1480	2390	1640	1830	1950	2000	1830	1980	2190

Refer to Exhibit 2-7. Consider a frequency distribution of the data that groups the data in classes of 1400 up to 1600, 1600 up to 1800, 1800 up to 2000, and so on. What is the approximate relative frequency of students who scored more than 1600 but less than 1800?

A. 0.17
B. 0.23
C. 0.40
D. 0.77

Seven of the 30 students, or about 0.23, scored between 1600 and 1800.

Distractors: Wrong answers include the proportion of students who scored less than 1600, less than 1800, and more than 1600.

AACSB: Analytic
Blooms: Apply
Difficulty: 2 Medium
Learning Objective: 02-03 Summarize quantitative data by forming frequency distributions.
Topic: Summarizing Quantitative Data

© 2014 by McGraw-Hill Education. This is proprietary material solely for authorized instructor use. Not authorized for sale or distribution in any manner. This document may not be copied, scanned, duplicated, forwarded, distributed, or posted on a website, in whole or part.

46. Exhibit 2-7.

Thirty students at Eastside High School took the SAT on the same Saturday. Their raw scores are given next.

1450	1620	1800	1740	1650	1710	1900	1910	1950	1820
1800	2010	1780	1840	1490	1590	2350	2260	1870	1530
1620	1480	2390	1640	1830	1950	2000	1830	1980	2190

Refer to Exhibit 2-7. Consider a frequency distribution of the data that groups the data in classes of 1400 up to 1600, 1600 up to 1800, 1800 up to 2000, and so on. What graphical tool would you use to display the cumulative relative frequency of the grouped data?

A. Ogive
B. Polygon
C. Pie chart
D. Bar chart

Ogives are used to display cumulative measures of quantitative data. Polygons are used to display the frequency and relative frequency of quantitative data, while pie charts and bar charts are used to display qualitative data.

AACSB: Analytic
Blooms: Remember
Difficulty: 1 Easy
Learning Objective: 02-04 Construct and interpret histograms; polygons; and ogives.
Topic: Summarizing Quantitative Data

© 2014 by McGraw-Hill Education. This is proprietary material solely for authorized instructor use. Not authorized for sale or distribution in any manner. This document may not be copied, scanned, duplicated, forwarded, distributed, or posted on a website, in whole or part.

47. Exhibit 2-8.

Consider the following frequency distribution.

Class	Frequency
12 up to 15	3
15 up to 18	6
18 up to 21	3
21 up to 24	4
24 up to 27	4

Refer to Exhibit 2-8. The total number of observations in the frequency distribution is _____.

A. 5
B. 6
C. 20
D. 24

Sum the frequency column to obtain the total number of observations in the frequency distribution, or 20.

Distractors: Wrong answers include the number of classes and the frequency in one of the classes.

AACSB: Analytic
Blooms: Apply
Difficulty: 1 Easy
Learning Objective: 02-03 Summarize quantitative data by forming frequency distributions.
Topic: Summarizing Quantitative Data

© 2014 by McGraw-Hill Education. This is proprietary material solely for authorized instructor use. Not authorized for sale or distribution in any manner. This document may not be copied, scanned, duplicated, forwarded, distributed, or posted on a website, in whole or part.

48. Exhibit 2-8.

Consider the following frequency distribution.

Class	Frequency
12 up to 15	3
15 up to 18	6
18 up to 21	3
21 up to 24	4
24 up to 27	4

Refer to Exhibit 2-8. How many observations are at least 15 but less than 18?

A. 3

B. 4

C. 5

D. 6

There are six observations in the class 15 up to 18.

AACSB: Analytic
Blooms: Apply
Difficulty: 1 Easy
Learning Objective: 02-03 Summarize quantitative data by forming frequency distributions.
Topic: Summarizing Quantitative Data

© 2014 by McGraw-Hill Education. This is proprietary material solely for authorized instructor use. Not authorized for sale or distribution in any manner. This document may not be copied, scanned, duplicated, forwarded, distributed, or posted on a website, in whole or part.

49. Exhibit 2-8.

Consider the following frequency distribution.

Class	Frequency
12 up to 15	3
15 up to 18	6
18 up to 21	3
21 up to 24	4
24 up to 27	4

Refer to Exhibit 2-8. How many observations are less than 21?

A. 6

B. 12

C. 18

D. 24

We sum the frequencies in the first three columns: 3 + 6 + 3 = 12.

AACSB: Analytic
Blooms: Apply
Difficulty: 2 Medium
Learning Objective: 02-03 Summarize quantitative data by forming frequency distributions.
Topic: Summarizing Quantitative Data

© 2014 by McGraw-Hill Education. This is proprietary material solely for authorized instructor use. Not authorized for sale or distribution in any manner. This document may not be copied, scanned, duplicated, forwarded, distributed, or posted on a website, in whole or part.

50. Exhibit 2-8.

Consider the following frequency distribution.

Class	Frequency
12 up to 15	3
15 up to 18	6
18 up to 21	3
21 up to 24	4
24 up to 27	4

Refer to Exhibit 2-8. What proportion of the observations are at least 15 but less than 18?

A. 0.20
B. 0.25
C. 0.30
D. 0.35

Six observations of the 20 total observations fall in the class of 15 up to 18: 6/20 = 0.30.

AACSB: Analytic
Blooms: Apply
Difficulty: 2 Medium
Learning Objective: 02-03 Summarize quantitative data by forming frequency distributions.
Topic: Summarizing Quantitative Data

© 2014 by McGraw-Hill Education. This is proprietary material solely for authorized instructor use. Not authorized for sale or distribution in any manner. This document may not be copied, scanned, duplicated, forwarded, distributed, or posted on a website, in whole or part.

51. Exhibit 2-8.

Consider the following frequency distribution.

Class	Frequency
12 up to 15	3
15 up to 18	6
18 up to 21	3
21 up to 24	4
24 up to 27	4

Refer to Exhibit 2-8. What proportion of the observations are less than 21?

A. 0.30

B. 0.60

C. 0.90

D. 1

We sum the frequencies in the first three columns and then divide by 20: (3 + 6 + 3)/20.

AACSB: Analytic
Blooms: Apply
Difficulty: 2 Medium
Learning Objective: 02-03 Summarize quantitative data by forming frequency distributions.
Topic: Summarizing Quantitative Data

© 2014 by McGraw-Hill Education. This is proprietary material solely for authorized instructor use. Not authorized for sale or distribution in any manner. This document may not be copied, scanned, duplicated, forwarded, distributed, or posted on a website, in whole or part.

52.

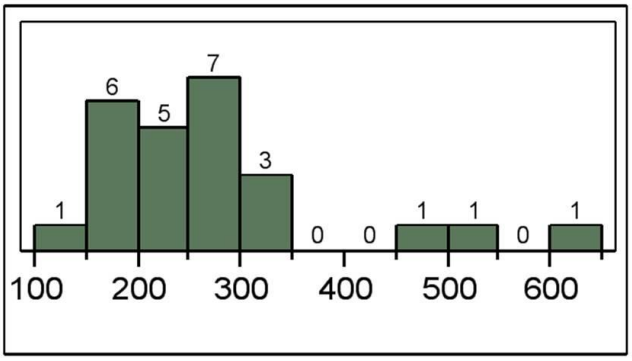

The following histogram represents the number of pages in each book within a collection. What is the frequency of books containing at least 250 but less than 300 pages?

A. 5
B. 6
C. 7
D. 12

AACSB: Analytic
Blooms: Apply
Difficulty: 1 Easy
Learning Objective: 02-03 Summarize quantitative data by forming frequency distributions.
Topic: Summarizing Quantitative Data

© 2014 by McGraw-Hill Education. This is proprietary material solely for authorized instructor use. Not authorized for sale or distribution in any manner. This document may not be copied, scanned, duplicated, forwarded, distributed, or posted on a website, in whole or part.

53.

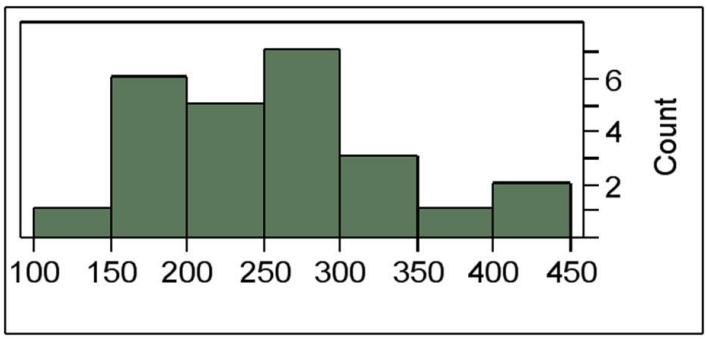

The following histogram represents the number of pages in each book within a collection. What is the frequency of books containing at least 200 but less than 250 pages?

A. 4

B. 5

C. 6

D. 7

Distractors: Wrong answers include frequencies in other classes.

AACSB: Analytic
Blooms: Apply
Difficulty: 1 Easy
Learning Objective: 02-03 Summarize quantitative data by forming frequency distributions.
Topic: Summarizing Quantitative Data

© 2014 by McGraw-Hill Education. This is proprietary material solely for authorized instructor use. Not authorized for sale or distribution in any manner. This document may not be copied, scanned, duplicated, forwarded, distributed, or posted on a website, in whole or part.

54.

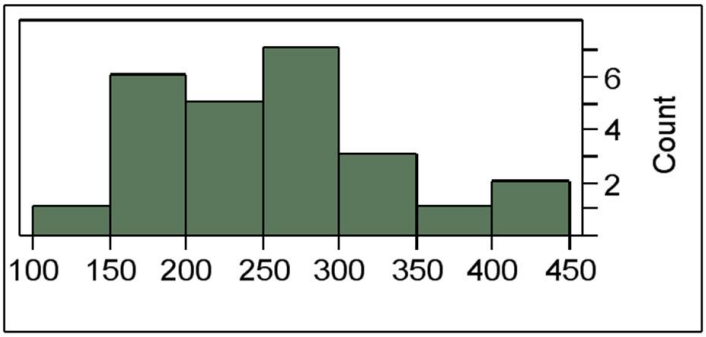

The following histogram represents the number of pages in each book within a collection. What is the frequency of books containing at least 250 but less than 400 pages?

A. 7
B. 10
C. 11
D. 12

Add the frequencies, 7, 3, and 1, for the classes 250 up to 300, 300 up to 350, and 350 up to 400.

Distractors: Wrong answers include frequency of a class and sum of frequencies in two classes.

AACSB: Analytic
Blooms: Apply
Difficulty: 2 Medium
Learning Objective: 02-03 Summarize quantitative data by forming frequency distributions.
Topic: Summarizing Quantitative Data

© 2014 by McGraw-Hill Education. This is proprietary material solely for authorized instructor use. Not authorized for sale or distribution in any manner. This document may not be copied, scanned, duplicated, forwarded, distributed, or posted on a website, in whole or part.

55. Exhibit 2-9.

An analyst constructed the following frequency distribution on the monthly returns for 50 selected stocks:

Class (in percent)	Frequency
–10 up to 0	8
0 up to 10	25
10 up to 20	15
20 up to 30	2

Refer to Exhibit 2-9. The number of stocks with returns of 0% up to 10% is _____.

A. 2
B. 8
C. 15
D. 25

Distractors: Wrong answers include the frequencies in the other classes.

AACSB: Analytic
Blooms: Apply
Difficulty: 1 Easy
Learning Objective: 02-03 Summarize quantitative data by forming frequency distributions.
Topic: Summarizing Quantitative Data

© 2014 by McGraw-Hill Education. This is proprietary material solely for authorized instructor use. Not authorized for sale or distribution in any manner. This document may not be copied, scanned, duplicated, forwarded, distributed, or posted on a website, in whole or part.

56. Exhibit 2-9.

An analyst constructed the following frequency distribution on the monthly returns for 50 selected stocks:

Class (in percent)	Frequency
–10 up to 0	8
0 up to 10	25
10 up to 20	15
20 up to 30	2

Refer to Exhibit 2-9. The number of stocks with returns of less than 10% is _____.

A. 8
B. 25
C. 33
D. 48

8 + 25 = 33

Distractors: Wrong answers include the frequencies in preceding class and frequency in relevant class.

AACSB: Analytic
Blooms: Apply
Difficulty: 2 Medium
Learning Objective: 02-03 Summarize quantitative data by forming frequency distributions.
Topic: Summarizing Quantitative Data

© 2014 by McGraw-Hill Education. This is proprietary material solely for authorized instructor use. Not authorized for sale or distribution in any manner. This document may not be copied, scanned, duplicated, forwarded, distributed, or posted on a website, in whole or part.

57. Exhibit 2-9.

An analyst constructed the following frequency distribution on the monthly returns for 50 selected stocks:

Class (in percent)	Frequency
–10 up to 0	8
0 up to 10	25
10 up to 20	15
20 up to 30	2

Refer to Exhibit 2-9. The proportion of stocks with returns of 0% up to 10% is _____.

A. 0.30
B. 0.50
C. 0.66
D. 0.80

25/50 = 0.50

Distractors: Wrong answers include the relative frequency in the preceding class and the cumulative relative frequency of the respective class.

AACSB: Analytic
Blooms: Apply
Difficulty: 2 Medium
Learning Objective: 02-03 Summarize quantitative data by forming frequency distributions.
Topic: Summarizing Quantitative Data

© 2014 by McGraw-Hill Education. This is proprietary material solely for authorized instructor use. Not authorized for sale or distribution in any manner. This document may not be copied, scanned, duplicated, forwarded, distributed, or posted on a website, in whole or part.

58. Exhibit 2-9.

An analyst constructed the following frequency distribution on the monthly returns for 50 selected stocks:

Class (in percent)	Frequency
–10 up to 0	8
0 up to 10	25
10 up to 20	15
20 up to 30	2

Refer to Exhibit 2-9. The proportion of stocks with returns of less than 10% is _____.

A. 0.30
B. 0.50
C. 0.66
D. 0.80

(8 + 25)/50 = 0.66

Distractors: Wrong answers include the relative frequencies in the preceding class and the respective class.

AACSB: Analytic
Blooms: Apply
Difficulty: 2 Medium
Learning Objective: 02-03 Summarize quantitative data by forming frequency distributions.
Topic: Summarizing Quantitative Data

© 2014 by McGraw-Hill Education. This is proprietary material solely for authorized instructor use. Not authorized for sale or distribution in any manner. This document may not be copied, scanned, duplicated, forwarded, distributed, or posted on a website, in whole or part.

59. Exhibit 2-10.

Automobiles traveling on a road with a posted speed limit of 65 miles per hour are checked for speed by a state police radar system. The following table is a frequency distribution of speeds.

Speed (miles per hour)	Frequency
45 up to 55	50
55 up to 65	325
65 up to 75	275
75 up to 85	25

Refer to Exhibit 2-10. How many of the cars traveled less than 75 miles per hour?

A. 275
B. 325
C. 650
D. 675

275 + 325 + 50 = 650

Distractors: Wrong answers include the frequency in the respective class, the frequency in the preceding class, and the total number of observations.

AACSB: Analytic
Blooms: Apply
Difficulty: 2 Medium
Learning Objective: 02-03 Summarize quantitative data by forming frequency distributions.
Topic: Summarizing Quantitative Data

© 2014 by McGraw-Hill Education. This is proprietary material solely for authorized instructor use. Not authorized for sale or distribution in any manner. This document may not be copied, scanned, duplicated, forwarded, distributed, or posted on a website, in whole or part.

60. Exhibit 2-10.

Automobiles traveling on a road with a posted speed limit of 65 miles per hour are checked for speed by a state police radar system. The following table is a frequency distribution of speeds.

Speed (miles per hour)	Frequency
45 up to 55	50
55 up to 65	325
65 up to 75	275
75 up to 85	25

Refer to Exhibit 2-10. What proportion of the cars traveled at least 55 but less than 65 miles per hour?

A. 0.33
B. 0.48
C. 0.56
D. 0.80

325/675 = 0.48

Distractors: Wrong answers include the relative frequency in the preceding class and the cumulative relative frequency of the relevant class.

AACSB: Analytic
Blooms: Apply
Difficulty: 2 Medium
Learning Objective: 02-03 Summarize quantitative data by forming frequency distributions.
Topic: Summarizing Quantitative Data

© 2014 by McGraw-Hill Education. This is proprietary material solely for authorized instructor use. Not authorized for sale or distribution in any manner. This document may not be copied, scanned, duplicated, forwarded, distributed, or posted on a website, in whole or part.

61. Exhibit 2-10.

Automobiles traveling on a road with a posted speed limit of 65 miles per hour are checked for speed by a state police radar system. The following table is a frequency distribution of speeds.

Speed (miles per hour)	Frequency
45 up to 55	50
55 up to 65	325
65 up to 75	275
75 up to 85	25

Refer to Exhibit 2-10. When using a polygon to graph quantitative data, what does each point represent?

A. The lower limit of a particular class and its width
B. The midpoint of a particular class and its associated frequency or relative frequency
C. The midpoint of a particular class and its associated cumulative frequency or cumulative relative frequency
D. The upper limit of a particular class and its associated cumulative frequency or cumulative relative frequency

AACSB: Analytic
Blooms: Remember
Difficulty: 1 Easy
Learning Objective: 02-04 Construct and interpret histograms; polygons; and ogives.
Topic: Summarizing Quantitative Data

© 2014 by McGraw-Hill Education. This is proprietary material solely for authorized instructor use. Not authorized for sale or distribution in any manner. This document may not be copied, scanned, duplicated, forwarded, distributed, or posted on a website, in whole or part.

62. The accompanying table shows students' scores from the final exam in a history course.

Scores	Cumulative Frequency
50 up to 60	12
60 up to 70	33
70 up to 80	64
80 up to 90	88
90 up to 100	100

How many of the students scored at least 70 but less than 90?

A. 24
B. 31
C. 55
D. 88

Eighty-eight students scored less than 90, and 33 students scored less than 70. The total that scored at least 70 but less than 90 equals the number that scored less than 90 minus the number that scored less than 70: 88 - 33 = 55.

Distractors: Wrong answers include totals for the other categories.

AACSB: Analytic
Blooms: Apply
Difficulty: 2 Medium
Learning Objective: 02-03 Summarize quantitative data by forming frequency distributions.
Topic: Summarizing Quantitative Data

© 2014 by McGraw-Hill Education. This is proprietary material solely for authorized instructor use. Not authorized for sale or distribution in any manner. This document may not be copied, scanned, duplicated, forwarded, distributed, or posted on a website, in whole or part.

63. The following table shows the number of payroll jobs the government added during the years it added jobs (since 1973). The jobs are in thousands.

Gov't Jobs Added	Frequency
100 up to 200	5
200 up to 300	8
300 up to 400	7
400 up to 500	5
500 up to 600	1

Approximately what percent of the time did the government add 200,000 or more jobs?

A. 19%
B. 50%
C. 77%
D. 81%

Sum the frequency of the intervals 200 up to 300, 300 up to 400, and so on, and divide by the total of 26: (8 + 7 + 5 + 1)/26 = 21/26 ≈ 0.81, or 81%.

Distractors: Wrong answers include jobs added for other categories.

AACSB: Analytic
Blooms: Apply
Difficulty: 2 Medium
Learning Objective: 02-03 Summarize quantitative data by forming frequency distributions.
Topic: Summarizing Quantitative Data

© 2014 by McGraw-Hill Education. This is proprietary material solely for authorized instructor use. Not authorized for sale or distribution in any manner. This document may not be copied, scanned, duplicated, forwarded, distributed, or posted on a website, in whole or part.

64. Exhibit 2-11.

The accompanying relative frequency distribution represents the last year car sales for the sales force at Kelly's Mega Used Car Center.

Car Sales	Relative Frequency
35 up to 45	0.07
45 up to 55	0.15
55 up to 65	0.31
65 up to 75	0.22
75 up to 85	0.25

Refer to Exhibit 2-11. If Kelly's employs 100 salespeople, how many of these salespeople have sold at least 35 but less than 45 cars in the last year?

A. 5
B. 7
C. 10
D. 15

0.07(100) = 7 employees

AACSB: Analytic
Blooms: Apply
Difficulty: 1 Easy
Learning Objective: 02-04 Construct and interpret histograms; polygons; and ogives.
Topic: Summarizing Quantitative Data

© 2014 by McGraw-Hill Education. This is proprietary material solely for authorized instructor use. Not authorized for sale or distribution in any manner. This document may not be copied, scanned, duplicated, forwarded, distributed, or posted on a website, in whole or part.

65. Exhibit 2-11.

The accompanying relative frequency distribution represents the last year car sales for the sales force at Kelly's Mega Used Car Center.

Car Sales	Relative Frequency
35 up to 45	0.07
45 up to 55	0.15
55 up to 65	0.31
65 up to 75	0.22
75 up to 85	0.25

Refer to Exhibit 2-11. If Kelly's employs 100 salespeople, how many of these salespeople have sold at least 45 but less than 65 cars in the last year?

A. 15
B. 31
C. 40
D. 46

(0.15 + 0.31)100 = 46 employees

Distractors: Wrong answers include relative frequencies of two classes times 100.

AACSB: Analytic
Blooms: Apply
Difficulty: 2 Medium
Learning Objective: 02-04 Construct and interpret histograms; polygons; and ogives.
Topic: Summarizing Quantitative Data

© 2014 by McGraw-Hill Education. This is proprietary material solely for authorized instructor use. Not authorized for sale or distribution in any manner. This document may not be copied, scanned, duplicated, forwarded, distributed, or posted on a website, in whole or part.

66. Exhibit 2-11.

The accompanying relative frequency distribution represents the last year car sales for the sales force at Kelly's Mega Used Car Center.

Car Sales	Relative Frequency
35 up to 45	0.07
45 up to 55	0.15
55 up to 65	0.31
65 up to 75	0.22
75 up to 85	0.25

Refer to Exhibit 2-11. If Kelly's employs 100 salespeople, how many of these salespeople have sold at least 65 cars in the last year?

A. 22
B. 25
C. 31
D. 47

(0.22 + 0.25)100 = 47 employees.

Distractors: Wrong answers include relative frequencies of two classes times 100.

AACSB: Analytic
Blooms: Remember
Difficulty: 2 Medium
Learning Objective: 02-04 Construct and interpret histograms; polygons; and ogives.
Topic: Summarizing Quantitative Data

© 2014 by McGraw-Hill Education. This is proprietary material solely for authorized instructor use. Not authorized for sale or distribution in any manner. This document may not be copied, scanned, duplicated, forwarded, distributed, or posted on a website, in whole or part.

67. When displaying quantitative data, what is an ogive used to plot?

A. Frequency or relative frequency of each class against the midpoint of the corresponding class
B. Cumulative frequency or cumulative relative frequency of each class against the upper limit of the corresponding class
C. Frequency or relative frequency of each class against the midpoint of the corresponding class and Cumulative frequency or cumulative relative frequency of each class against the upper limit of the corresponding class
D. None of the Answers

AACSB: Analytic
Blooms: Remember
Difficulty: 1 Easy
Learning Objective: 02-04 Construct and interpret histograms; polygons; and ogives.
Topic: Summarizing Quantitative Data

68. How does an ogive differ from a polygon?

A. An ogive is used for qualitative data, while a polygon is used for quantitative data.
B. An ogive is used for quantitative data, while a polygon is used for qualitative data.
C. An ogive is a graphical depiction of a frequency or relative distribution, while a polygon is a graphical depiction of a cumulative frequency or cumulative relative frequency distribution.
D. An ogive is a graphical depiction of a cumulative frequency or cumulative relative frequency distribution, while a polygon is a graphical depiction of a frequency or relative frequency distribution.

AACSB: Analytic
Blooms: Understand
Difficulty: 1 Easy
Learning Objective: 02-04 Construct and interpret histograms; polygons; and ogives.
Topic: Summarizing Qualitative Data

© 2014 by McGraw-Hill Education. This is proprietary material solely for authorized instructor use. Not authorized for sale or distribution in any manner. This document may not be copied, scanned, duplicated, forwarded, distributed, or posted on a website, in whole or part.

69.

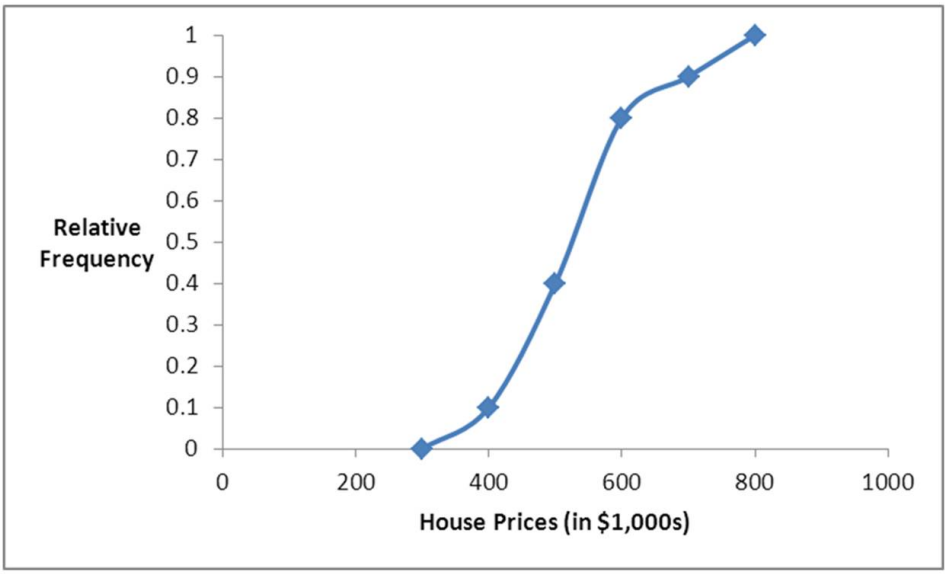

Exhibit 2-12.

Recent home sales in a suburb of Washington, D.C., are shown in the accompanying ogive.

Refer to Exhibit 2-12. Approximate the percentage of houses that sold for less than $600,000.

A. 60%
B. 70%
C. 80%
D. 90%

Draw a vertical line from the tick mark for 600 on the *x* axis; this crosses the ogive at approximately 0.8.

AACSB: Analytic
Blooms: Apply
Difficulty: 1 Easy
Learning Objective: 02-04 Construct and interpret histograms; polygons; and ogives.
Topic: Summarizing Quantitative Data

© 2014 by McGraw-Hill Education. This is proprietary material solely for authorized instructor use. Not authorized for sale or distribution in any manner. This document may not be copied, scanned, duplicated, forwarded, distributed, or posted on a website, in whole or part.

70.

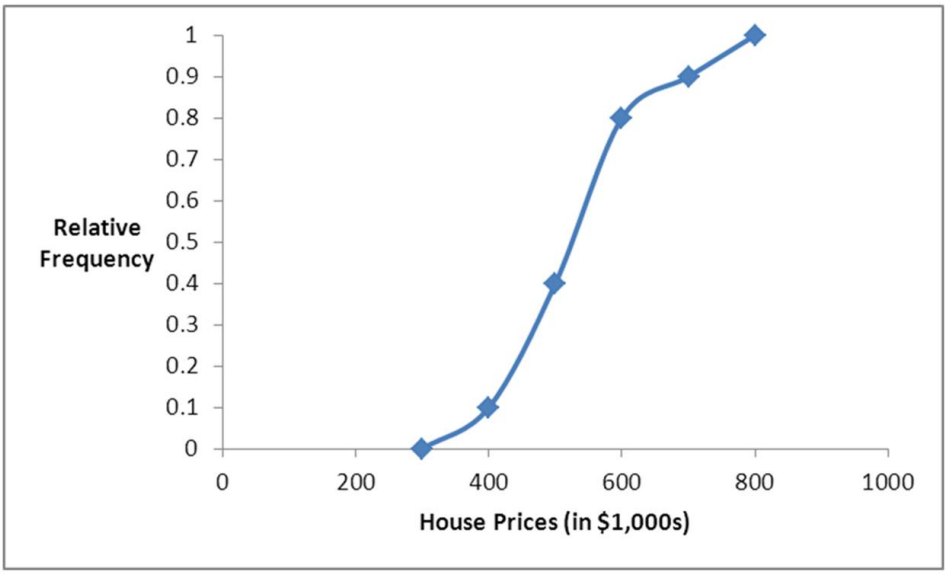

Exhibit 2-12.

Recent home sales in a suburb of Washington, D.C., are shown in the accompanying ogive.

Refer to Exhibit 2-12. Approximate the percentage of houses that sold for more than $500,000.

A. 40%
B. 50%
C. 60%
D. 70%

Draw a vertical line from about 500 on the *x* axis; this crosses the ogive at approximately 0.4. So about 40% of the houses sold for less than $500,000, which implies that about 60% sold for more than $500,000.

AACSB: Analytic
Blooms: Apply
Difficulty: 2 Medium
Learning Objective: 02-04 Construct and interpret histograms; polygons; and ogives.
Topic: Summarizing Quantitative Data

© 2014 by McGraw-Hill Education. This is proprietary material solely for authorized instructor use. Not authorized for sale or distribution in any manner. This document may not be copied, scanned, duplicated, forwarded, distributed, or posted on a website, in whole or part.

71.

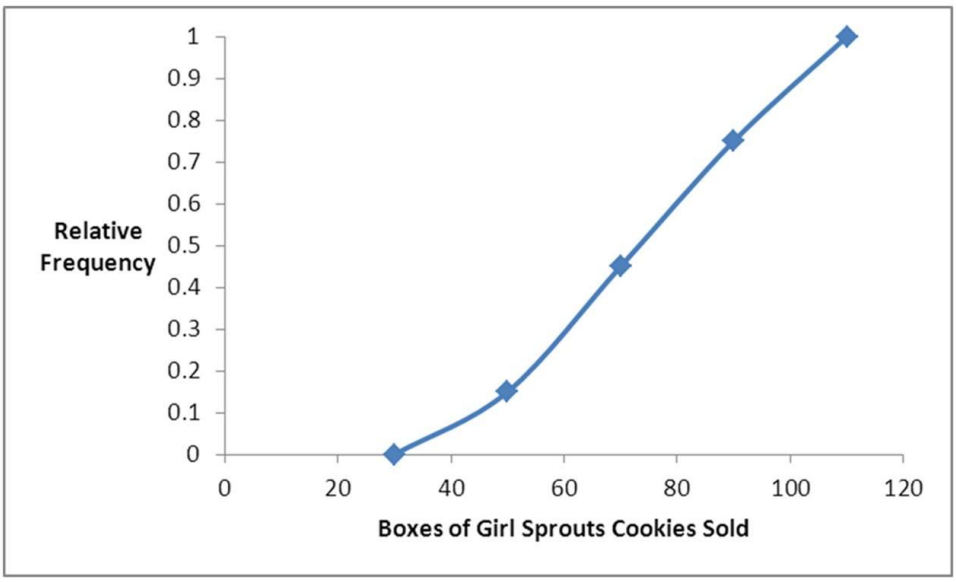

Exhibit 2-13.

The organization of the Girl Sprouts has completed its annual cookie drive. The sales are reported in the accompanying ogive.

Refer to Exhibit 2-13. Approximate the percentage of girls who sold less than 90 boxes of cookies.

A. 45%
B. 55%
C. 65%
D. 75%

Draw a vertical line from the approximate location for 90 on the *x* axis; this crosses the ogive at approximately 0.75.

AACSB: Analytic
Blooms: Apply
Difficulty: 1 Easy
Learning Objective: 02-04 Construct and interpret histograms; polygons; and ogives.
Topic: Summarizing Quantitative Data

© 2014 by McGraw-Hill Education. This is proprietary material solely for authorized instructor use. Not authorized for sale or distribution in any manner. This document may not be copied, scanned, duplicated, forwarded, distributed, or posted on a website, in whole or part.

72.

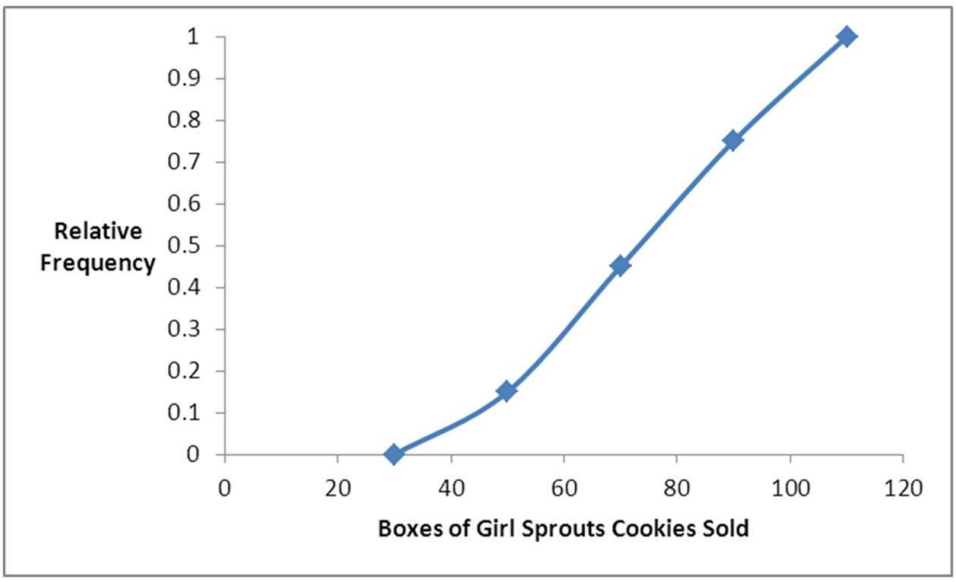

Exhibit 2-13.

The organization of the Girl Sprouts has completed its annual cookie drive. The sales are reported in the accompanying ogive.

Refer to Exhibit 2-13. Approximate the percentage of girls who sold more than 70 boxes of cookies.

A. 45%
B. 55%
C. 65%
D. 75%

Draw a vertical line from the approximate location for 70 on the *x* axis; this crosses the ogive at approximately 0.45, so about 45% of the Girl Sprouts sold less than 70 boxes, which implies that about 55% of the Girl Sprouts sold more than 70 boxes.

AACSB: Analytic
Blooms: Apply
Difficulty: 2 Medium
Learning Objective: 02-04 Construct and interpret histograms; polygons; and ogives.
Topic: Summarizing Quantitative Data

© 2014 by McGraw-Hill Education. This is proprietary material solely for authorized instructor use. Not authorized for sale or distribution in any manner. This document may not be copied, scanned, duplicated, forwarded, distributed, or posted on a website, in whole or part.

73. A stem-and-leaf diagram is constructed by separating each value of a data set into two parts. What are these parts?

A. Stem consisting of the last digit and leaf consisting of the leftmost digits
B. Stem consisting of the leftmost digits and leaf consisting of the second digit
C. Stem consisting of the second digit and leaf consisting of the last digit
D. Stem consisting of the leftmost digits and leaf consisting of the last digit

AACSB: Analytic
Blooms: Remember
Difficulty: 1 Easy
Learning Objective: 02-05 Construct and interpret a stem-and-leaf diagram.
Topic: Stem-and-Leaf Diagrams

74. Exhibit 2-14.

In the accompanying stem-and-leaf diagram, the values in the stem and leaf portions represent 10s and 1s digits, respectively.

Stem	Leaf
1	3 5 6 8 8 9
2	0 1 2 2 3 5 6 6 8 8 8 9
3	0 1 2 2 8
4	2 2

Refer to Exhibit 2-14. Which of the following numbers appears in the stem-and-leaf diagram?

A. 3800
B. 380
C. 38
D. 3.8

AACSB: Analytic
Blooms: Apply
Difficulty: 1 Easy
Learning Objective: 02-05 Construct and interpret a stem-and-leaf diagram.
Topic: Stem-and-Leaf Diagrams

© 2014 by McGraw-Hill Education. This is proprietary material solely for authorized instructor use. Not authorized for sale or distribution in any manner. This document may not be copied, scanned, duplicated, forwarded, distributed, or posted on a website, in whole or part.

75. **Exhibit 2-14.**

In the accompanying stem-and-leaf diagram, the values in the stem and leaf portions represent 10s and 1s digits, respectively.

Stem	Leaf
1	3 5 6 8 8 9
2	0 1 2 2 3 5 6 6 8 8 8 9
3	0 1 2 2 8
4	2 2

Refer to Exhibit 2-14. What would be the frequency of the class 35 up to 45, that is $\{x, 35 \leq x < 45\}$?

A. 0

B. 1

C. 2

D. 3

The observations in this class would be 38, 42, and 42.

AACSB: Analytic

Blooms: Apply

Difficulty: 2 Medium

Learning Objective: 02-05 Construct and interpret a stem-and-leaf diagram.

Topic: Stem-and-Leaf Diagrams

© 2014 by McGraw-Hill Education. This is proprietary material solely for authorized instructor use. Not authorized for sale or distribution in any manner. This document may not be copied, scanned, duplicated, forwarded, distributed, or posted on a website, in whole or part.

76. **Exhibit 2-14.**

In the accompanying stem-and-leaf diagram, the values in the stem and leaf portions represent 10s and 1s digits, respectively.

Stem	Leaf
1	3 5 6 8 8 9
2	0 1 2 2 3 5 6 6 8 8 8 9
3	0 1 2 2 8
4	2 2

Refer to Exhibit 2-14. How many values are at least 25 but less than 35?

A. 10

B. 11

C. 12

D. 13

These values are 25, 26, 26, 28, 28, 28, 29, 30, 31, 32, and 32.

AACSB: Analytic
Blooms: Apply
Difficulty: 2 Medium
Learning Objective: 02-05 Construct and interpret a stem-and-leaf diagram.
Topic: Stem-and-Leaf Diagrams

© 2014 by McGraw-Hill Education. This is proprietary material solely for authorized instructor use. Not authorized for sale or distribution in any manner. This document may not be copied, scanned, duplicated, forwarded, distributed, or posted on a website, in whole or part.

77. Exhibit 2-14.

In the accompanying stem-and-leaf diagram, the values in the stem and leaf portions represent 10s and 1s digits, respectively.

Stem	Leaf
1	3 5 6 8 8 9
2	0 1 2 2 3 5 6 6 8 8 8 9
3	0 1 2 2 8
4	2 2

Refer to Exhibit 2-14. Find the frequency associated with data values that are more than 28.

A. 8
B. 9
C. 10
D. 11

These values are 29, 30, 31, 32, 32, 38, 42, and 42.

AACSB: Analytic
Blooms: Remember
Difficulty: 2 Medium
Learning Objective: 02-05 Construct and interpret a stem-and-leaf diagram.
Topic: Stem-and-Leaf Diagrams

© 2014 by McGraw-Hill Education. This is proprietary material solely for authorized instructor use. Not authorized for sale or distribution in any manner. This document may not be copied, scanned, duplicated, forwarded, distributed, or posted on a website, in whole or part.

78. **Exhibit 2-14.**

In the accompanying stem-and-leaf diagram, the values in the stem and leaf portions represent 10s and 1s digits, respectively.

Stem	Leaf
1	3 5 6 8 8 9
2	0 1 2 2 3 5 6 6 8 8 8 9
3	0 1 2 2 8
4	2 2

Refer to Exhibit 2-14. The stem-and-leaf diagram shows that the distribution is _____.

A. symmetric
B. positively skewed
C. negatively skewed
D. None of the Answers

A stem-and-leaf diagram is basically a histogram on its side. When turned, it reveals a distribution with a few extreme values to the right. Thus, it is positively skewed.

AACSB: Analytic
Blooms: Remember
Difficulty: 2 Medium
Learning Objective: 02-05 Construct and interpret a stem-and-leaf diagram.
Topic: Stem-and-Leaf Diagrams

© 2014 by McGraw-Hill Education. This is proprietary material solely for authorized instructor use. Not authorized for sale or distribution in any manner. This document may not be copied, scanned, duplicated, forwarded, distributed, or posted on a website, in whole or part.

79. The following stem-and-leaf diagram shows the speeds in miles per hour (mph) of 14 cars approaching a toll booth on a bridge in Oakland, California.

Stem	Leaf
2	5 6 6 7 9
3	4 7 7 8 9
4	0 0 2 3

How many of the cars were traveling faster than 25 mph but slower than 40 mph?

A. 8
B. 9
C. 10
D. 12

26, 26, 27, 29, 34, 37, 37, 38, 39

Distractors: Wrong answers include one more, one less, and the total, including 25 and 40.

AACSB: Analytic
Blooms: Apply
Difficulty: 2 Medium
Learning Objective: 02-05 Construct and interpret a stem-and-leaf diagram.
Topic: Stem-and-Leaf Diagrams

© 2014 by McGraw-Hill Education. This is proprietary material solely for authorized instructor use. Not authorized for sale or distribution in any manner. This document may not be copied, scanned, duplicated, forwarded, distributed, or posted on a website, in whole or part.

80. The following stem-and-leaf diagram shows the last 20 dividend payments (in cents) paid by Proctor and Gamble.

Stem	Leaf
3	1 5 5 5 5
4	0 0 0 0 4 4 4 4 4 8 8 8
5	3 3 3

The most common dividend payment is _____.

A. 0.35
B. 0.40
C. 0.44
D. 0.48

Proctor and Gamble paid dividend payments of 0.44 five times.

Distractors: Other wrong answers include other dividend payments.

AACSB: Analytic
Blooms: Apply
Difficulty: 2 Medium
Learning Objective: 02-05 Construct and interpret a stem-and-leaf diagram.
Topic: Stem-and-Leaf Diagrams

81. What may be revealed from a scatterplot?

A. No relationship between two variables
B. A linear relationship between two variables
C. A curvilinear relationship between two variables
D. All of the Answers

All of the relationships mentioned may be seen in a scatterplot. The relationships may also be categorized as positive or negative.

AACSB: Analytic

© 2014 by McGraw-Hill Education. This is proprietary material solely for authorized instructor use. Not authorized for sale or distribution in any manner. This document may not be copied, scanned, duplicated, forwarded, distributed, or posted on a website, in whole or part.

Blooms: Understand
Difficulty: 1 Easy
Learning Objective: 02-06 Construct and interpret a scatterplot.
Topic: Scatterplots

82.

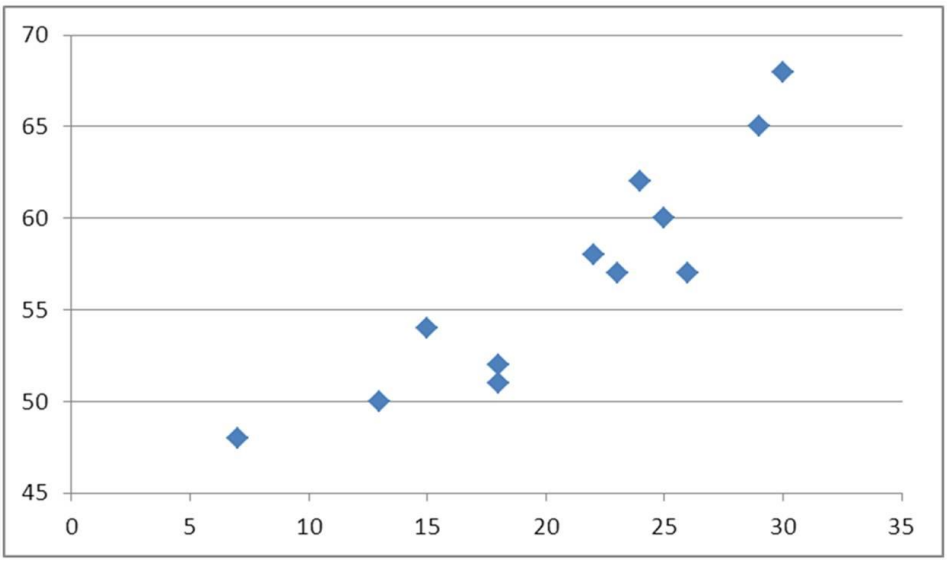

What type of relationship is indicated in the scatterplot?

A. No relationship
B. A negative linear relationship
C. A negative curvilinear relationship
D. A positive linear or curvilinear relationship

When looking at the plotted points, the variables have a positive relationship (*y* tends to increase as *x* increases), and the relationship appears linear or slightly curvilinear.

AACSB: Analytic
Blooms: Apply
Difficulty: 1 Easy
Learning Objective: 02-06 Construct and interpret a scatterplot.
Topic: Scatterplots

© 2014 by McGraw-Hill Education. This is proprietary material solely for authorized instructor use. Not authorized for sale or distribution in any manner. This document may not be copied, scanned, duplicated, forwarded, distributed, or posted on a website, in whole or part.

83.

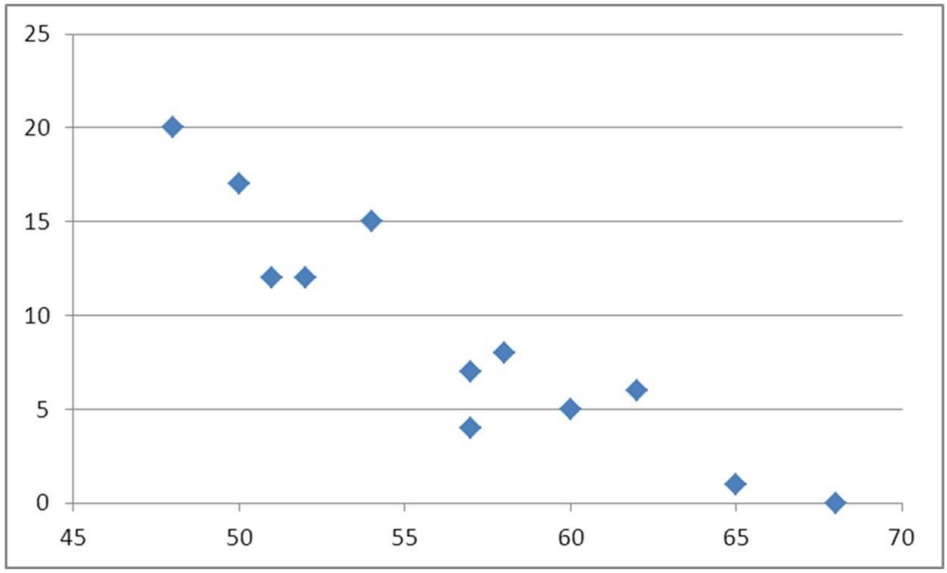

What type of relationship is indicated in the scatterplot?

A. No relationship

B. A negative linear relationship

C. A positive linear relationship

D. A positive curvilinear relationship

When looking at the plotted points, the variables have a negative relationship (*y* tends to decrease as *x* increases), and the relationship looks linear.

AACSB: Analytic
Blooms: Apply
Difficulty: 1 Easy
Learning Objective: 02-06 Construct and interpret a scatterplot.
Topic: Scatterplots

© 2014 by McGraw-Hill Education. This is proprietary material solely for authorized instructor use. Not authorized for sale or distribution in any manner. This document may not be copied, scanned, duplicated, forwarded, distributed, or posted on a website, in whole or part.

84.

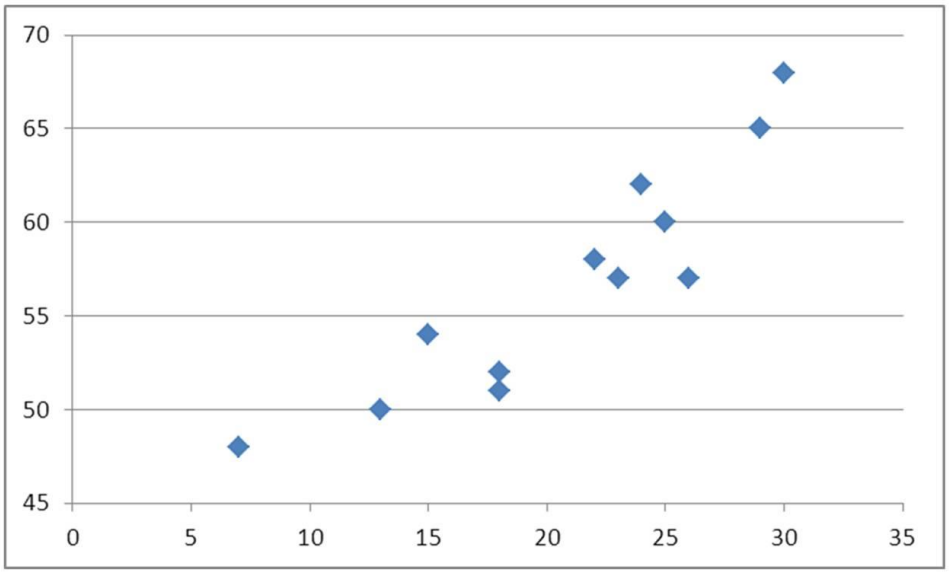

What type of relationship is indicated in the scatterplot?

A. No relationship

B. A negative linear relationship

C. A negative curvilinear relationship

D. A positive linear or curvilinear relationship

When looking at the plotted points, the variables have a positive relationship (*y* tends to increase as *x* increases), and the relationship looks linear or curvilinear.

AACSB: Analytic
Blooms: Apply
Difficulty: 1 Easy
Learning Objective: 02-06 Construct and interpret a scatterplot.
Topic: Scatterplots

© 2014 by McGraw-Hill Education. This is proprietary material solely for authorized instructor use. Not authorized for sale or distribution in any manner. This document may not be copied, scanned, duplicated, forwarded, distributed, or posted on a website, in whole or part.

85. Use the following data to construct a scatterplot. What type of relationship is implied?

x	3	6	10	14	18	23
y	34	28	20	12	5	0

A. No relationship
B. A positive relationship
C. A negative relationship
D. Not enough information to answer

As x increases, y decreases. Therefore, the data have a negative relationship.

AACSB: Analytic
Blooms: Analyze
Difficulty: 2 Medium
Learning Objective: 02-05 Construct and interpret a stem-and-leaf diagram.
Topic: Scatterplots

86. Use the following data to construct a scatterplot. What type of relationship is implied?

x	1	5	9	14	18	23
y	2	4	7	12	15	20

A. No relationship
B. A positive relationship
C. A negative relationship
D. Not enough information to answer

As x increases, y increases. Therefore, the data have a positive relationship.

AACSB: Analytic
Blooms: Remember
Difficulty: 2 Medium
Learning Objective: 02-05 Construct and interpret a stem-and-leaf diagram.
Topic: Scatterplots

© 2014 by McGraw-Hill Education. This is proprietary material solely for authorized instructor use. Not authorized for sale or distribution in any manner. This document may not be copied, scanned, duplicated, forwarded, distributed, or posted on a website, in whole or part.

87.

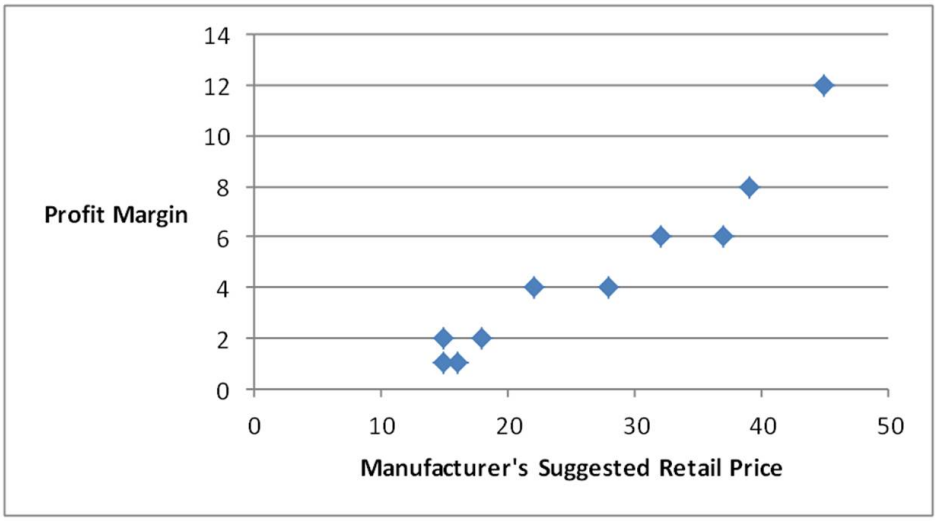

A car dealership created a scatterplot showing the manufacturer's retail price and profit margin for the cars they have on their lot.

As the manufacturer's suggested retail price increases, the profit margin tends to:

A. increase.
B. decrease.
C. stay the same.
D. None of the Answers

The graph shows that the higher the MSRP, the higher the profit margin.

Distractors: All plausible answers.

AACSB: Analytic
Blooms: Apply
Difficulty: 1 Easy
Learning Objective: 02-05 Construct and interpret a stem-and-leaf diagram.
Topic: Scatterplots

Short Answer Questions

© 2014 by McGraw-Hill Education. This is proprietary material solely for authorized instructor use. Not authorized for sale or distribution in any manner. This document may not be copied, scanned, duplicated, forwarded, distributed, or posted on a website, in whole or part.

88. A survey of 400 unemployed people was completed at a job fair. Each person was asked to categorize his/her job interests. The accompanying relative frequency distribution was constructed.

Field	Relative Frequency
Management	0.15
Business and financial operations	0.20
Computer and mathematical	0.10
Life, physical, and social science	0.30
Community and social service	0.25

a. Construct the corresponding frequency distribution. How many of these people designated that the computer and mathematical industry was their job interest?
b. Construct a pie chart.

a. See the table below for the frequency distribution. Forty people designated that the computer and mathematical field was their job interest.

Field	Relative Frequency	Frequency
Management	0.15	60
Business and financial operations	0.20	80
Computer and mathematical	0.10	40
Life, physical, and social science	0.30	120
Community and social service	0.25	100

© 2014 by McGraw-Hill Education. This is proprietary material solely for authorized instructor use. Not authorized for sale or distribution in any manner. This document may not be copied, scanned, duplicated, forwarded, distributed, or posted on a website, in whole or part.

b. 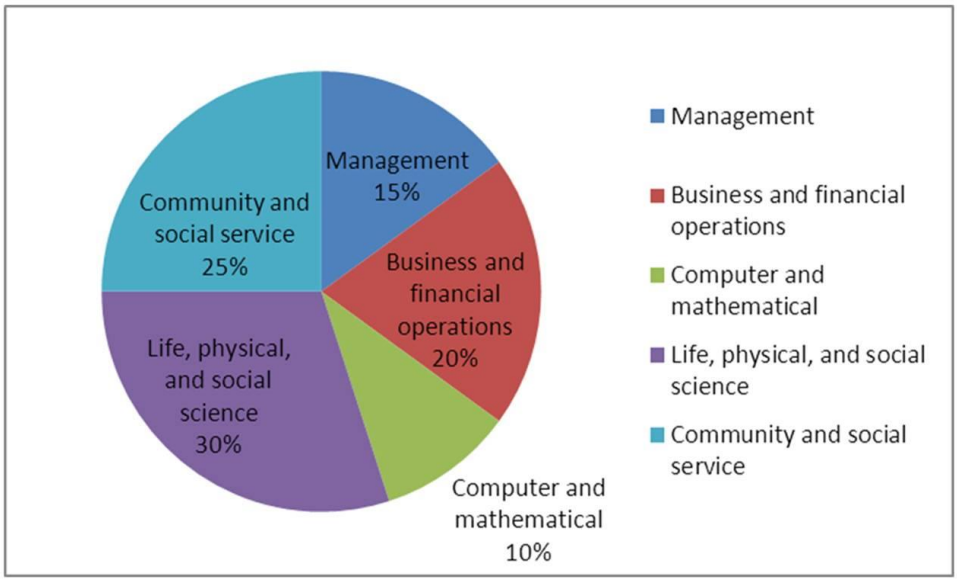

Feedback: In order to construct the frequency distribution, multiply each relative frequency by 400, the sample size. For the pie chart, each segment corresponds to the relative frequency for each job category.

AACSB: Analytic
Blooms: Apply
Difficulty: 1 Easy
Learning Objective: 02-01 Summarize qualitative data by forming frequency distributions.
Learning Objective: 02-02 Construct and interpret pie charts and bar charts.
Topic: Summarizing Qualitative Data

© 2014 by McGraw-Hill Education. This is proprietary material solely for authorized instructor use. Not authorized for sale or distribution in any manner. This document may not be copied, scanned, duplicated, forwarded, distributed, or posted on a website, in whole or part.

89. A hair stylist records the hair color of her 25 most recent appointments, classifying the color as blonde, brown, black, or red. Her data set is displayed next.

Red	Blonde	Black	Red	Blonde
Blonde	Black	Blonde	Red	Blonde
Brown	Black	Red	Blonde	Brown
Brown	Red	Black	Black	Red
Brown	Black	Brown	Blonde	Blonde

a. Construct a frequency and relative frequency distribution of the hair color of the stylist's customers.

b. Construct a pie chart. Which hair color is the most common among the stylist's customers?

c. Create a bar chart to display the frequency distribution. How many customers had black hair?

a.

Hair Color	Frequency	Relative Frequency
Black	6	0.24
Blonde	8	0.32
Brown	5	0.20
Red	6	0.24

b. The most common hair color is blonde.

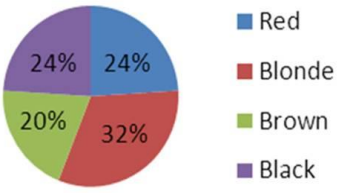

c. Six customers have black hair.

© 2014 by McGraw-Hill Education. This is proprietary material solely for authorized instructor use. Not authorized for sale or distribution in any manner. This document may not be copied, scanned, duplicated, forwarded, distributed, or posted on a website, in whole or part.

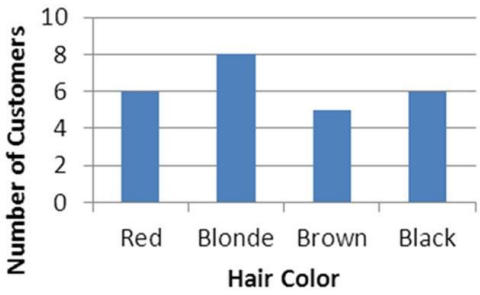

Feedback: In order to construct a pie chart in Excel, select both columns of data, and then select Insert > Pie > 2-D Pie. Choose the option at the top left. In order to construct a bar chart in Excel, select both columns of data, and then select Insert > Column > 2-D Column. Choose the option at the top left. See instructions in text for other formatting options.

AACSB: Analytic
Blooms: Create
Difficulty: 2 Medium
Learning Objective: 02-02 Construct and interpret pie charts and bar charts.
Topic: Summarizing Qualitative Data

© 2014 by McGraw-Hill Education. This is proprietary material solely for authorized instructor use. Not authorized for sale or distribution in any manner. This document may not be copied, scanned, duplicated, forwarded, distributed, or posted on a website, in whole or part.

90. The following table lists some of the busiest ports in the world based on the number of containers in 2010.

Location of Port	Number of Containers (in millions)
Shanghai	29
Singapore	28
Hong Kong	24
Rotterdam	11
Los Angeles	7
New York	5

Construct a pie chart to summarize the data. Approximately what percent of the total number of containers go through Hong Kong?

23% of the containers traveled through Hong Kong.

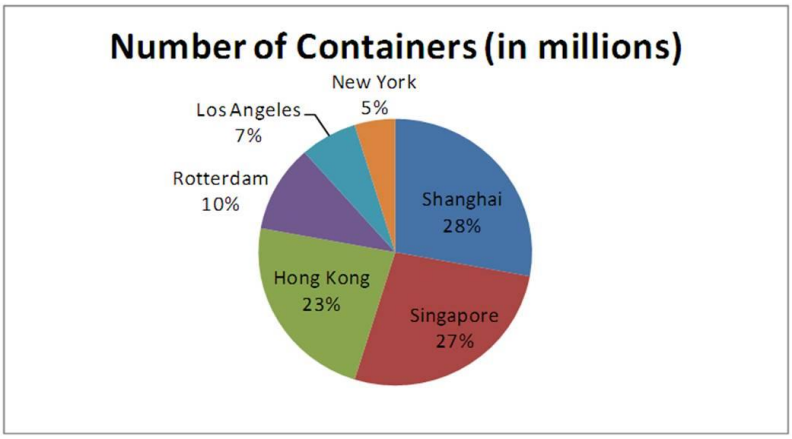

Feedback: In order to construct a pie chart in Excel, select both columns of data, and then select Insert > Pie > 2-D Pie. Choose the option at the top left. See instructions in the text for other formatting options. Twenty-four million out of 104 million containers went through Hong Kong. 24/104 = 23%.

AACSB: Analytic
Blooms: Apply
Difficulty: 1 Easy
Learning Objective: 02-02 Construct and interpret pie charts and bar charts.

© 2014 by McGraw-Hill Education. This is proprietary material solely for authorized instructor use. Not authorized for sale or distribution in any manner. This document may not be copied, scanned, duplicated, forwarded, distributed, or posted on a website, in whole or part.

91.

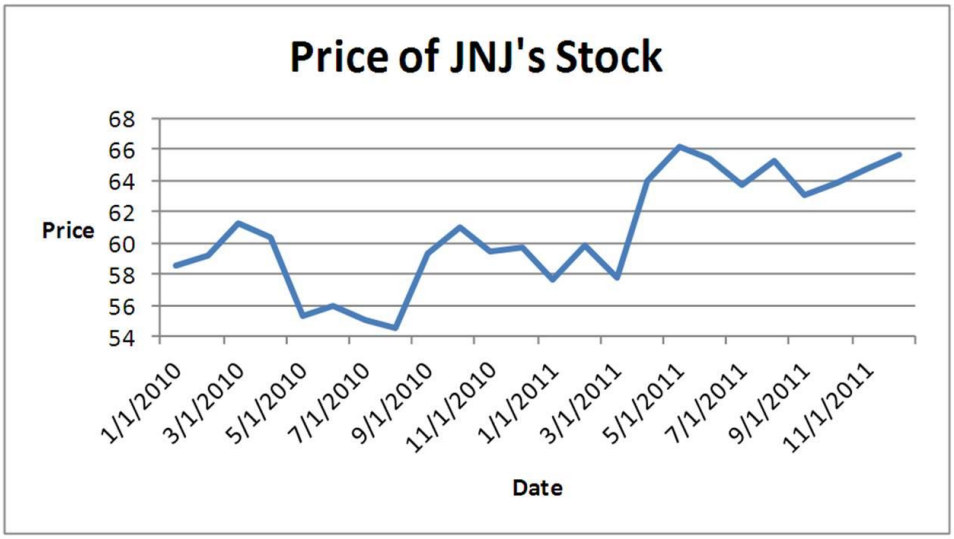

Johnson and Johnson (JNJ) is a consumer staples company. Consumer staples are products people need and buy even during times of financial hardship. Do you think JNJ will have a volatile stock price? Does the accompanying graph accurately depict the volatility of JNJ stock? Explain.

Consumer staples companies tend to have stable stocks. No, the graph does not accurately depict the volatility of JNJ stock. The vertical axis starts at 54 and should start at zero.

AACSB: Analytic
Blooms: Apply
Difficulty: 1 Easy
Learning Objective: 02-02 Construct and interpret pie charts and bar charts.
Topic: Summarizing Qualitative Data

© 2014 by McGraw-Hill Education. This is proprietary material solely for authorized instructor use. Not authorized for sale or distribution in any manner. This document may not be copied, scanned, duplicated, forwarded, distributed, or posted on a website, in whole or part.

92. Each month the Bureau of Labor Statistics reports the number of people (in thousands) employed in the United States by age. The accompanying frequency distribution shows the results for August 2011 (Source: http://data.bls.gov/pdq/SurveyOutputServlet).

Age	Frequency
16 to 19	4794
20 to 24	13,273
25 to 34	30,789
35 to 44	30,021
45 to 54	32,798
55 and over	28,660

a. Construct a relative frequency distribution. What proportion of workers is between 20 and 24 years old?

b. Construct a cumulative relative frequency distribution. What proportion of workers is younger than 35 years old?

c.

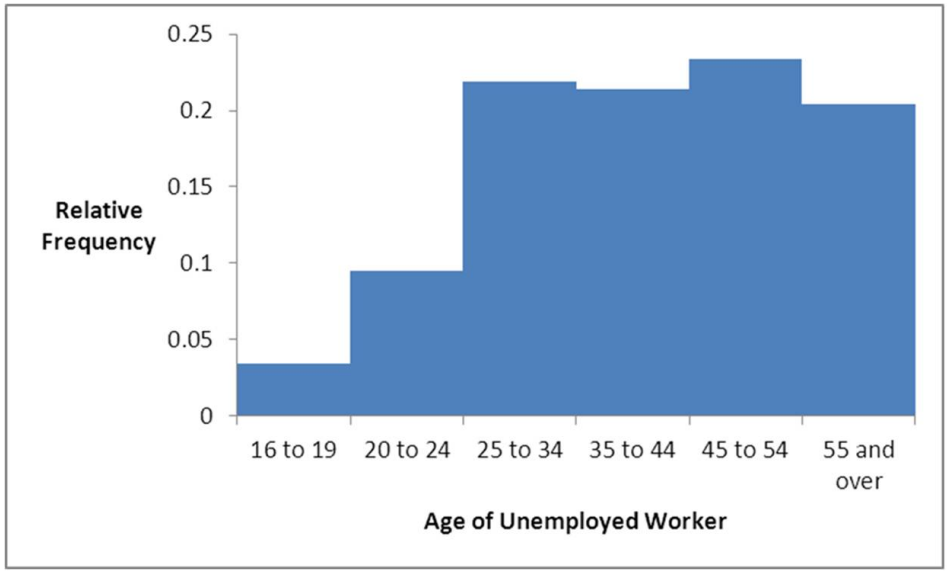

Construct a relative frequency histogram.

a. See the accompanying table; 0.095.

b. See the accompanying table; 0.348.

Age	Frequency	Relative Frequency	Cumulative Relative Frequency
16 to 19	4794	0.034	0.034
20 to 24	13,273	0.095	0.129
25 to 34	30,789	0.219	0.348
35 to 44	30,021	0.214	0.562
45 to 54	32,798	0.234	0.796
55 and over	28,660	0.204	1

c.

© 2014 by McGraw-Hill Education. This is proprietary material solely for authorized instructor use. Not authorized for sale or distribution in any manner. This document may not be copied, scanned, duplicated, forwarded, distributed, or posted on a website, in whole or part.

Feedback: First find the total number of people surveyed by summing the frequency column (*n* = 140,335).

a. In order to find the relative frequency for each class, divide each class's frequency by *n*; so the proportion of workers that are between 20 and 24 years old is 13,273/140,335 = 0.095.
b. In order to find the cumulative relative frequency for each class, take each class's relative frequency and add it to the preceding relative frequencies. So the proportion of workers that are younger than 35 years old is 0.034 + 0.095 + 0.219 = 0.348.
c. In order to construct a relative frequency histogram by hand, let the width of each rectangle equal the width of the class, and its height equal the corresponding relative frequency. In order to construct a relative frequency histogram in Excel, put the class column and the relative frequency column next to one another in the spreadsheet. Select both columns simultaneously and then choose Insert > Column > 2-D Column. Choose the option at the top left. See instructions in the text for other formatting options.

AACSB: Analytic
Blooms: Apply
Difficulty: 2 Medium
Learning Objective: 02-03 Summarize quantitative data by forming frequency distributions.
Learning Objective: 02-04 Construct and interpret histograms; polygons; and ogives.
Topic: Summarizing Quantitative Data

© 2014 by McGraw-Hill Education. This is proprietary material solely for authorized instructor use. Not authorized for sale or distribution in any manner. This document may not be copied, scanned, duplicated, forwarded, distributed, or posted on a website, in whole or part.

93. The following table displays the top 40 American League batting averages of the 2011 season.

Player	Batting Average	Player	Batting Average
Miguel Cabrera	0.344	Yunel Escobar	0.290
Adrian Gonzalez	0.338	Vladimir Guerrero	0.290
Michael Young	0.338	Alberto Callaspo	0.288
Victor Martinez	0.33	Howard Kendrick	0.285
Jacoby Ellsbury	0.321	Jeff Francoeur	0.285
David Ortiz	0.309	Nick Markakis	0.284
Dustin Pedroia	0.307	Michael Cuddyer	0.284
Casey Kotchman	0.306	Adam Jones	0.280
Melky Cabrera	0.305	Elvis Andrus	0.279
Alex Gordon	0.303	Erick Aybar	0.279
Jose Bautista	0.302	Juan Pierre	0.279
Robinson Cano	0.302	Matt Joyce	0.277
Paul Konerko	0.300	Asdrubal Cabrera	0.273
Jhonny Peralta	0.299	Edwin Encarnacion	0.272
Josh Hamilton	0.298	Ichiro Suzuki	0.272
Derek Jeter	0.297	Peter Bourjos	0.271
Adrian Beltre	0.296	J.J. Hardy	0.269
Alex Avila	0.295	Alexei Ramirez	0.269
Eric Hosmer	0.293	Ben Zobrist	0.269
Billy Butler	0.291	Delmon Young	0.268

Source: http://www.espn.com.

a. Construct frequency, relative frequency, and cumulative relative frequency distributions that group the data in classes of 0.265 up to 0.280, 0.280 up to 0.295, 0.295 up to 0.310, and so on.
b. How many of these players have a batting average above 0.340? What proportion of these players has a batting average of at least 0.280 but below 0.295? What percentage of these players has a batting average below 0.325?
c. Construct a relative frequency histogram. Is the distribution symmetric? If not, is it positively or negatively skewed?
d. Construct an ogive.
e. Using the ogive, approximately what proportion of the players in this group has a batting average above 0.290?

© 2014 by McGraw-Hill Education. This is proprietary material solely for authorized instructor use. Not authorized for sale or distribution in any manner. This document may not be copied, scanned, duplicated, forwarded, distributed, or posted on a website, in whole or part.

a.

Batting Average	Frequency	Relative Frequency	Cumulative Relative Frequency
0.265–0.280	12	0.30	0.3
0.280–0.295	10	0.25	0.55
0.295–0.310	13	0.325	0.875
0.310–0.325	1	0.025	0.9
0.325–0.340	3	0.075	0.975
0.340–0.355	1	0.025	1

b. One player has a batting average above 0.340; 0.25 of the players have a batting average of at least 0.280 but less than 0.295; 90% of the players have batting averages below 0.325.

c. The distribution is not symmetric; it is positively skewed.

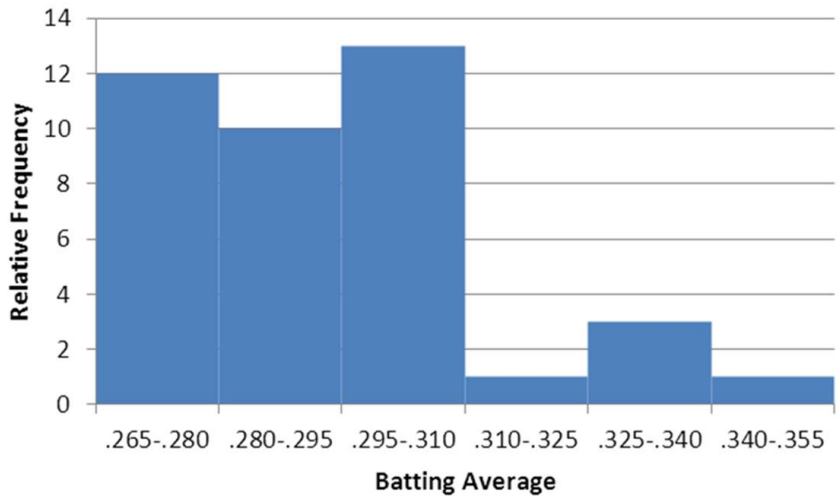

d.

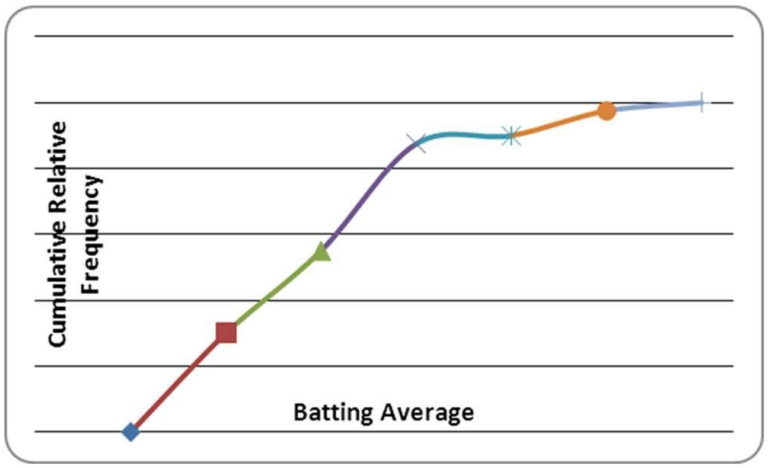

© 2014 by McGraw-Hill Education. This is proprietary material solely for authorized instructor use. Not authorized for sale or distribution in any manner. This document may not be copied, scanned, duplicated, forwarded, distributed, or posted on a website, in whole or part.

e. Approximately 0.55

Feedback: a. To construct the frequency distribution, count the number of players whose batting average falls in each class. To construct a relative frequency distribution, divide the frequency of each class by the total number of observations (in this case, 40). To construct the cumulative relative frequency distribution, take the relative distribution and add it to the preceding class's cumulative relative frequency. For the lowest class, the cumulative relative frequency is simply the relative frequency of that class.
b. Use the distributions computed in part a. to answer these questions.
c. Since the distribution has a tail toward the right, we are able to say that it is positively skewed. In order to construct a relative frequency histogram by hand, let the width of each rectangle equal the width of the class, and its height equal the corresponding relative frequency. In order to construct a relative frequency histogram in Excel, put the class column and the relative frequency column next to one another in the spreadsheet. Select both columns simultaneously and then choose Insert > Column > 2-D Column. Choose the option at the top left. See instructions in the text for other formatting options.
d. To construct an ogive in Excel, create a table with two columns. In the left column, put the upper limit of each class, and in the right column put the cumulative relative frequency or cumulative percent frequency. In the first row of this table, insert the lower bound of the first class in the left column and a 0 in the right column. Select both columns simultaneously and then choose Insert > Scatter and pick the option given at the top right (a scatterplot with a smooth line connecting the points).
e. Draw a vertical line up from .290 on the horizontal axis of the ogive. This intersects the ogive at about 0.45, so about 45% of this group of players have a batting average less than .290. Therefore, about 55% have a batting average greater than .290.

AACSB: Analytic
Blooms: Apply
Difficulty: 3 Hard
Learning Objective: 02-04 Construct and interpret histograms; polygons; and ogives.
Topic: Summarizing Quantitative Data

© 2014 by McGraw-Hill Education. This is proprietary material solely for authorized instructor use. Not authorized for sale or distribution in any manner. This document may not be copied, scanned, duplicated, forwarded, distributed, or posted on a website, in whole or part.

94. The following table shows analyst sentiment ratings for the 30 stocks listed in the Dow Jones Industrial Average.

7	4	6	8	4	9
4	2	2	4	6	4
5	6	5	3	8	4
9	6	2	9	7	8
4	3	9	4	6	7

a. Construct a frequency distribution, relative frequency distribution, cumulative frequency distribution and relative cumulative frequency distribution using classes of 2 up to 4, 4 up to 6, 6 up to 8, and 8 up to 10.

b. Construct a histogram that summarizes the data.

c. What percentage of the stocks in the Dow Jones Industrial Average received a sentiment rating less than 8?

d. What percentage of the stocks in the Dow Jones Industrial Average received a sentiment rating of 6 or more?

a.

Sentiment Rating	Frequency	Relative Frequency	Cumulative Frequency	Cumulative Relative Frequency
2 up to 4	5	5/30 = 0.1667	5	5/30 = 0.1667
4 up to 6	10	10/30 = 0.3333	5 + 10 = 15	15/30 = 0.5000
6 up to 8	8	8/30 = 0.2667	15 + 8 = 23	23/30 = 0.7667
8 up to 10	7	7/30 = 0.2334	23 + 7 = 30	30/30 = 1
Total	30	1		

b.

© 2014 by McGraw-Hill Education. This is proprietary material solely for authorized instructor use. Not authorized for sale or distribution in any manner. This document may not be copied, scanned, duplicated, forwarded, distributed, or posted on a website, in whole or part.

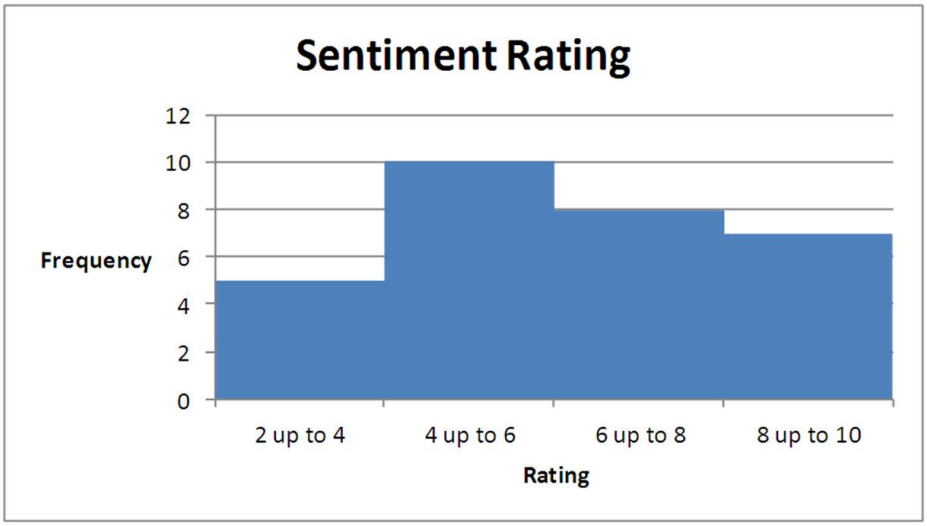

c. About 77%

d. 50%

Feedback: c. 23/30 ≈ 0.77 or about 77%. See cumulative relative frequency distribution in part a.

d. 15/30 = 0.5 or 50%. See cumulative relative frequency distribution in part a.

AACSB: Analytic

Blooms: Apply

Difficulty: 2 Medium

Learning Objective: 02-03 Summarize quantitative data by forming frequency distributions.

Learning Objective: 02-04 Construct and interpret histograms; polygons; and ogives.

Topic: Summarizing Quantitative Data

© 2014 by McGraw-Hill Education. This is proprietary material solely for authorized instructor use. Not authorized for sale or distribution in any manner. This document may not be copied, scanned, duplicated, forwarded, distributed, or posted on a website, in whole or part.

95. The accompanying cumulative relative frequency distribution shows a summary of the scores from an Algebra II exam at a local high school. Twenty students took the exam.

Class	Cumulative Relative Frequency
51–60	0.05
61–70	0.20
71–80	0.45
81–90	0.80
91–100	1.00

a. Construct the relative frequency distribution. What proportion of students scored between 81 and 90?

b. Construct the frequency distribution. How many students scored between 71 and 80?

c.

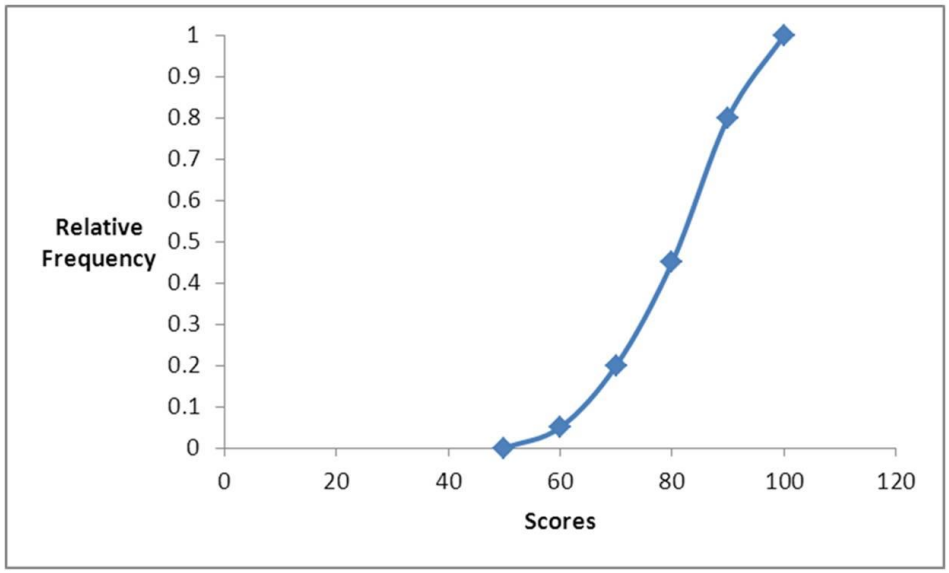

Construct an ogive. What is the approximate percentage of students that scored less than 85?

a. See accompanying table; 0.35

b. See accompanying table; 5

Class	Cumulative Relative Frequency	Relative Frequency	Frequency
51–60	0.05	0.05	1
61–70	0.20	0.15	3
71–80	0.45	0.25	5
81–90	0.80	0.35	7
91–100	1.00	0.20	4

c. Approximately 60% of students scored less than 85.

© 2014 by McGraw-Hill Education. This is proprietary material solely for authorized instructor use. Not authorized for sale or distribution in any manner. This document may not be copied, scanned, duplicated, forwarded, distributed, or posted on a website, in whole or part.

Feedback: a. In order to find the relative frequency for each class, subtract each class's cumulative relative frequency from the preceding cumulative relative frequency; so the proportion of students that scored between 81 and 90 is 0.80 - 0.45 = 0.35.
b. In order to find the frequency for each class, multiply each class's relative frequency by N (N = 20); so the number of students that scored between 71 and 80 is 0.25 × 20 = 5.
c. In order to construct an ogive, we plot the five points corresponding to the upper class limits and their cumulative relative frequencies. In addition, we add one point being the first class lower limit with a zero value. See instructions in the text for plotting an ogive in Excel. We then draw a vertical line at the score 85 (not shown) until it intersects the curve. At the intersection, draw a horizontal line to the y axis—it intersects at approximately 0.60, or 60%.

AACSB: Analytic
Blooms: Apply
Difficulty: 2 Medium
Learning Objective: 02-04 Construct and interpret histograms; polygons; and ogives.
Topic: Summarizing Quantitative Data

© 2014 by McGraw-Hill Education. This is proprietary material solely for authorized instructor use. Not authorized for sale or distribution in any manner. This document may not be copied, scanned, duplicated, forwarded, distributed, or posted on a website, in whole or part.

96. The dividend yields of the stocks in an investor's portfolio are shown in the following cumulative relative frequency distribution.

Dividend Yield	Cumulative Relative Frequency
0% up to 2%	0.55
2% up to 4%	0.85
4% up to 6%	0.90
6% up to 8%	0.96
8% up to 10%	1

a. Construct an ogive.

b. Approximately what percent of the stocks had a dividend yield of 3% or larger?

a.

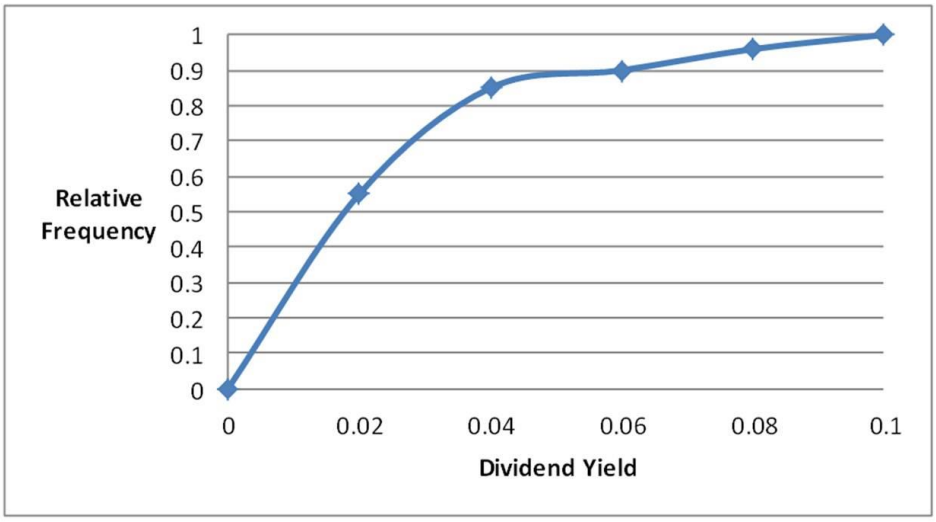

b. Approximately 30% of the stocks had a dividend yield of 3% or greater.

Feedback: In order to construct an ogive, we plot the five points corresponding to the upper class limits and their cumulative relative frequencies. In addition, we add one point being the first class lower limit with a zero value. See instructions in the text for plotting an ogive in Excel. We then draw a vertical line at the score .03 (not shown) until it intersects the curve. At the intersection, draw a horizontal line to the y axis—it intersects at approximately 0.70. One minus 0.7 equals 0.3, which is the approximate proportion with dividend yields of 3% or more.

© 2014 by McGraw-Hill Education. This is proprietary material solely for authorized instructor use. Not authorized for sale or distribution in any manner. This document may not be copied, scanned, duplicated, forwarded, distributed, or posted on a website, in whole or part.

AACSB: Analytic
Blooms: Apply
Difficulty: 1 Easy
Learning Objective: 02-04 Construct and interpret histograms; polygons; and ogives.
Topic: Summarizing Quantitative Data

97. Construct a stem-and-leaf diagram with the following data set:

3.2	1.3	2.1	2.4	4.3	3.1	3.2	1.1	1.4	2.5
2.4	2.9	3.8	1.7	2.3	1.2	3.2	1.4	1.5	2.6

Is the distribution symmetric?

Stem	Leaf
1	1 2 3 4 4 5 7
2	1 3 4 4 5 6 9
3	1 2 2 2 8
4	3

No, the distribution is positively skewed.

Feedback: Sort the data from lowest value to highest value, grouping by the left-most digit. Write the left-most digit in the left-hand column. In the right column, write the right-most digit of each data point, separated by a space, in ascending order. By turning the stem-and-leaf diagram on its side, we notice that the distribution has a tail toward the right. The distribution is therefore positively skewed.

AACSB: Analytic
Blooms: Create
Difficulty: 2 Medium
Learning Objective: 02-05 Construct and interpret a stem-and-leaf diagram.
Topic: Stem-and-Leaf Diagrams

© 2014 by McGraw-Hill Education. This is proprietary material solely for authorized instructor use. Not authorized for sale or distribution in any manner. This document may not be copied, scanned, duplicated, forwarded, distributed, or posted on a website, in whole or part.

98. Construct a stem-and-leaf diagram for the following data set:

74	75	63	62	56	79	58	79	53	49
78	69	74	72	53	72	64	65	67	77

Is the distribution symmetric?

Stem	Leaf
4	9
5	3 3 6 8
6	2 3 4 5 7 9
7	2 2 4 4 5 7 8 9 9

No, the distribution is negatively skewed.

Feedback: Sort the data from lowest value to highest value, grouping by the left-most digit. Write the left-most digit in the left-hand column. In the right column, write the right-most digit of each data point, separated by a space, in ascending order. By turning the stem-and-leaf diagram on its side, we notice that the distribution has a tail toward the left. The distribution is therefore negatively skewed.

AACSB: Analytic
Blooms: Create
Difficulty: 2 Medium
Learning Objective: 02-05 Construct and interpret a stem-and-leaf diagram.
Topic: Stem-and-Leaf Diagrams

© 2014 by McGraw-Hill Education. This is proprietary material solely for authorized instructor use. Not authorized for sale or distribution in any manner. This document may not be copied, scanned, duplicated, forwarded, distributed, or posted on a website, in whole or part.

99. The following table shows average wind speeds (in miles per hour) during 15 major fires in California.

44	55	22
32	29	24
47	33	32
27	58	39
38	51	41

Construct a stem-and-leaf diagram. Were most of these storms fueled by 45+ mile-per-hour winds? Explain.

No, most of the time the average wind speed was below 45 mph; only 4 out of the 15 storms had average wind speeds exceeding 45 mph.

Stem	Leaf
2	2 4 7 9
3	2 2 3 8 9
4	1 4 7
5	1 5 8

Feedback: • Sort data, then group according to the 10s digit.

20s 22, 24, 27, 29
30s 32, 32, 33, 38, 39
40s 41, 44, 47
50s 51, 55, 58

• Write the 10s digits in the left-hand column.
• Draw a line next to the 10s digit.
• On the right-hand side of the line, write the 1s digit for each number.

Stem	Leaf
2	2 4 7 9
3	2 2 3 8 9
4	1 4 7
5	1 5 8

© 2014 by McGraw-Hill Education. This is proprietary material solely for authorized instructor use. Not authorized for sale or distribution in any manner. This document may not be copied, scanned, duplicated, forwarded, distributed, or posted on a website, in whole or part.

AACSB: Analytic
Blooms: Apply
Difficulty: 2 Medium
Learning Objective: 02-05 Construct and interpret a stem-and-leaf diagram.
Topic: Stem-and-Leaf Diagrams

© 2014 by McGraw-Hill Education. This is proprietary material solely for authorized instructor use. Not authorized for sale or distribution in any manner. This document may not be copied, scanned, duplicated, forwarded, distributed, or posted on a website, in whole or part.

100. The following table shows the prices (in $1,000s) of the last 15 trucks sold at a Toyota dealership.

32	21	26
33	23	24
31	22	17
25	18	23
22	19	35

Construct a stem-and-leaf diagram. Given this diagram, estimate the price that a potential buyer would likely pay for a Toyota truck.

A potential buyer of a Toyota truck is likely to pay in the low to mid $20s (in thousands).

Stem	Leaf
1	7 8 9
2	1 2 2 3 3 4 5 6
3	1 2 3 5

Feedback: • Sort data, then group according to the 10s digit.

10s 17, 18, 19
20s 21, 22, 22, 23, 23, 24, 25, 26
30s 31, 32, 33, 35

• Write the 10s digits in the left-hand column.
• Draw a line next to the 10s digit.
• On the right-hand side of the line, write the 1s digit for each number.

Stem	Leaf
1	7 8 9
2	1 2 2 3 3 4 5 6
3	1 2 3 5

AACSB: Analytic
Blooms: Apply
Difficulty: 2 Medium
Learning Objective: 02-05 Construct and interpret a stem-and-leaf diagram.
Topic: Stem-and-Leaf Diagrams

© 2014 by McGraw-Hill Education. This is proprietary material solely for authorized instructor use. Not authorized for sale or distribution in any manner. This document may not be copied, scanned, duplicated, forwarded, distributed, or posted on a website, in whole or part.

101. The following data represent the ages of patients in the cardiac section of the local hospital. Construct a stem-and-leaf diagram. Comment on whether or not the distribution is symmetric.

48, 53, 60, 61, 62, 63, 70, 70, 72, 77, 78, 79, 80, 82, 87, 88, 90

Stem	Leaf
4	8
5	3
6	0 1 2 3
7	0 0 2 7 8 9
8	0 2 7 8
9	0

The distribution is not symmetric; it is slightly negatively skewed.

Feedback: • Since the numbers are already sorted, begin by grouping according to the 10s digit.

40s 48
50s 53
60s 60, 61, 62, 63
70s 70, 70, 72, 77, 78, 79
80s 80, 82, 87, 88
90s 90

• Write the 10s digits in the left-hand column.
• Draw a line next to the 10s digit.
• On the right-hand side of the line, write the 1s digit for each number.

4 | 8
5 | 3
6 | 0 1 2 3
7 | 0 0 2 7 8 9
8 | 0 2 7 8
9 | 0

AACSB: Analytic
Blooms: Apply
Difficulty: 2 Medium
Learning Objective: 02-05 Construct and interpret a stem-and-leaf diagram.
Topic: Stem-and-Leaf Diagrams

© 2014 by McGraw-Hill Education. This is proprietary material solely for authorized instructor use. Not authorized for sale or distribution in any manner. This document may not be copied, scanned, duplicated, forwarded, distributed, or posted on a website, in whole or part.

© 2014 by McGraw-Hill Education. This is proprietary material solely for authorized instructor use. Not authorized for sale or distribution in any manner. This document may not be copied, scanned, duplicated, forwarded, distributed, or posted on a website, in whole or part.

102.

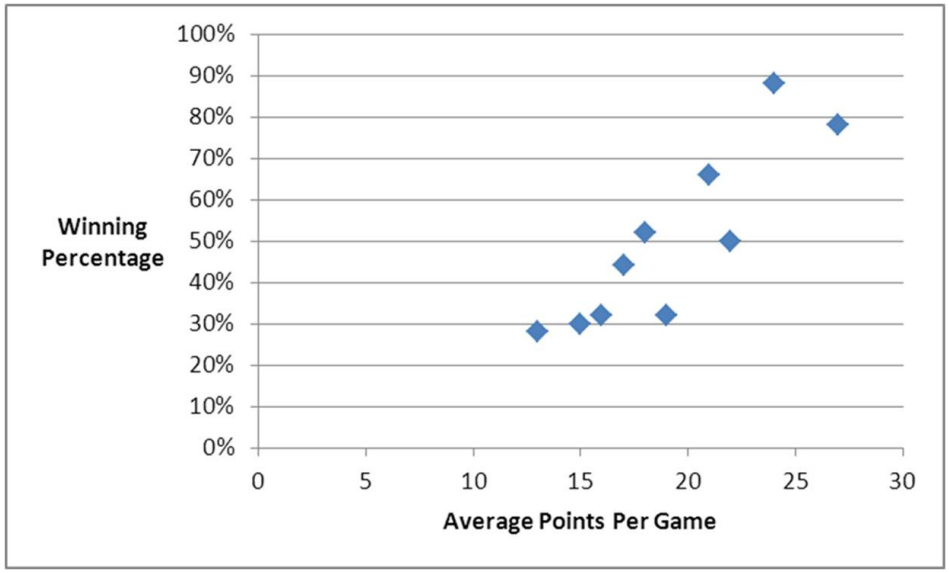

A high school football league recorded the average points scored per game, as well as the winning percentage, for the 10 teams in the league.

Points per Game	Winning Percentage
24	88%
21	66%
27	78%
13	28%
16	32%
18	52%
15	30%
17	44%
19	32%
22	50%

Construct a scatterplot. Does scoring more points appear to be associated with a higher winning percentage?

Teams with higher points per game tend to have a higher winning percentage.

Feedback: To construct the scatterplot, plot each team's points per game-winning percentage combination, where, in our answer key, the points per game correspond to the value on the horizontal axis, and the winning percentage corresponds to the value on the vertical axis. Since

© 2014 by McGraw-Hill Education. This is proprietary material solely for authorized instructor use. Not authorized for sale or distribution in any manner. This document may not be copied, scanned, duplicated, forwarded, distributed, or posted on a website, in whole or part.

the relationship is clearly positive (as one variable gets larger, the other tends to get larger as well), teams that score more points tend to have a higher winning percentage.

AACSB: Analytic
Blooms: Apply
Difficulty: 2 Medium
Learning Objective: 02-06 Construct and interpret a scatterplot.
Topic: Scatterplots

103.

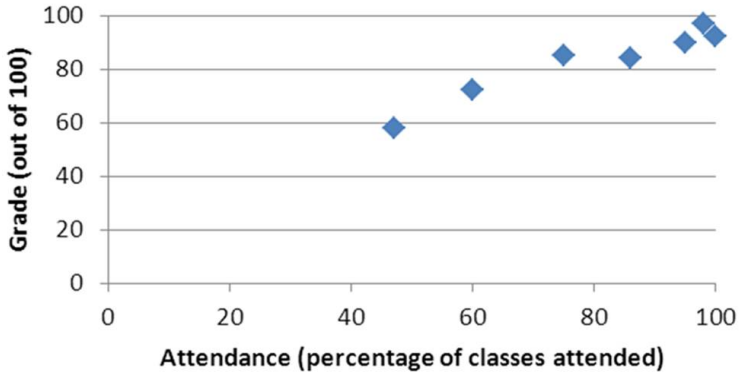

A statistics instructor computes the grade and percentage of classes that each of his students attends. Construct a scatterplot from the data displayed next. Does a relationship exist between attendance and grade?

Attendance	47	60	75	86	95	98	100
Grade	58	72	85	84	90	97	92

Yes, there appears to be a positive relationship.

Feedback: To construct the scatterplot, plot each attendance-grade combination, where, in our answer key, the attendance corresponds to the value on the horizontal axis and the grade corresponds to the value on the vertical axis. Since a clear positive relationship exists, we are able to say that the two variables are related.

AACSB: Analytic
Blooms: Create
Difficulty: 2 Medium
Learning Objective: 02-06 Construct and interpret a scatterplot.
Topic: Scatterplots

© 2014 by McGraw-Hill Education. This is proprietary material solely for authorized instructor use. Not authorized for sale or distribution in any manner. This document may not be copied, scanned, duplicated, forwarded, distributed, or posted on a website, in whole or part.

© 2014 by McGraw-Hill Education. This is proprietary material solely for authorized instructor use. Not authorized for sale or distribution in any manner. This document may not be copied, scanned, duplicated, forwarded, distributed, or posted on a website, in whole or part.

Visit TestBankDeal.com to get complete for all chapters